COLEÇÃO AGRINHO 7

ATIVIDADES DE MATEMÁTICA

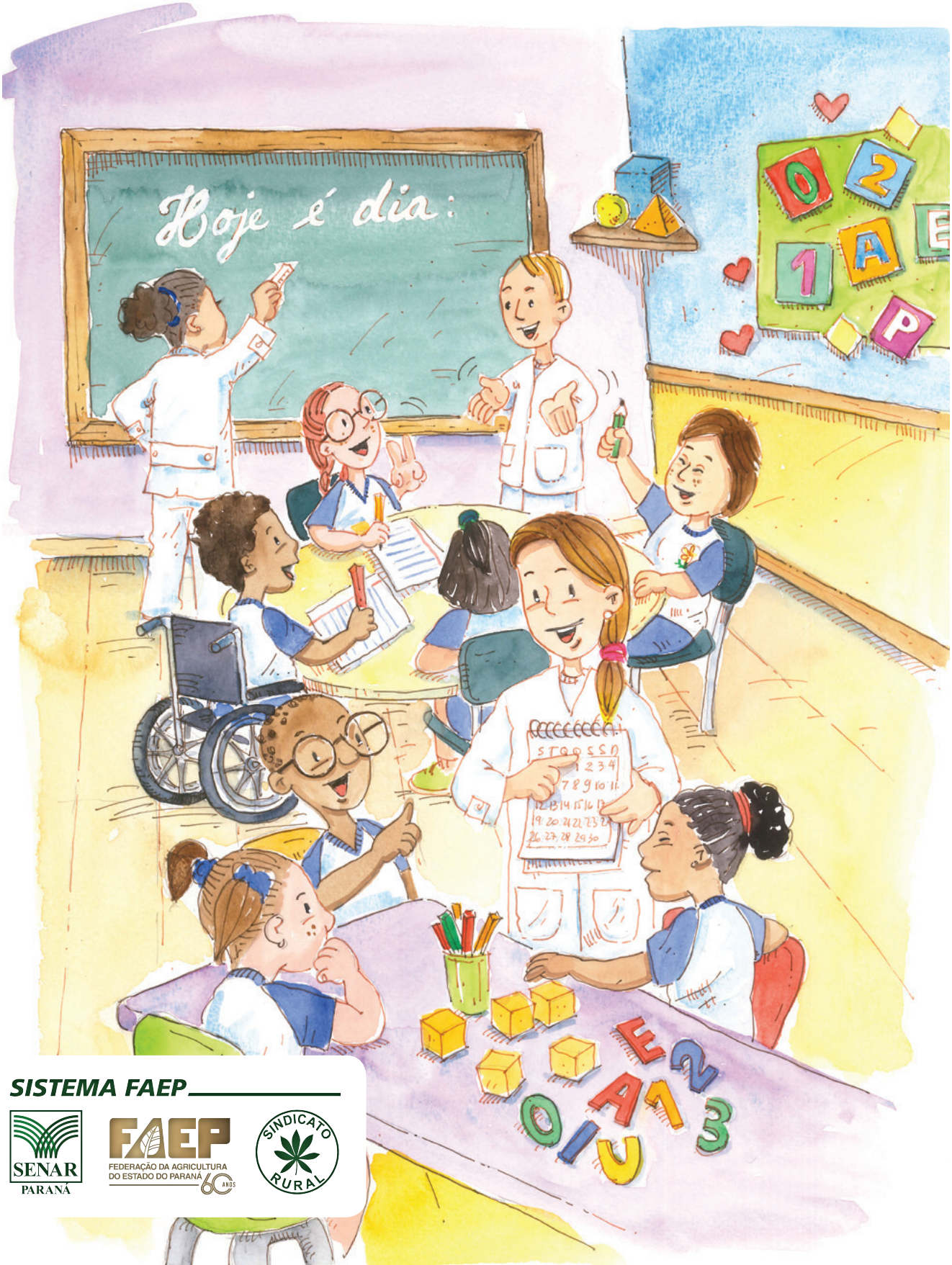

SISTEMA FAEP

SENAR PARANÁ

FAEP FEDERAÇÃO DA AGRICULTURA DO ESTADO DO PARANÁ 60 ANOS

SINDICATO RURAL

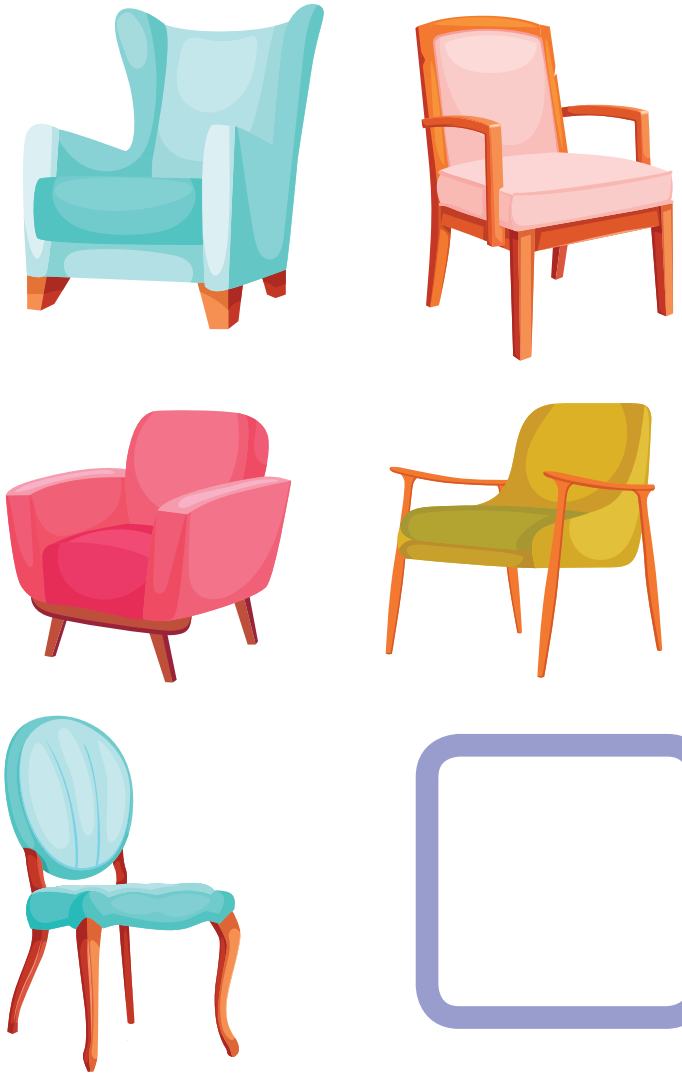

CONTE A QUANTIDADE DE CADEIRAS
E ESCREVA O NÚMERO NO QUADRADO.

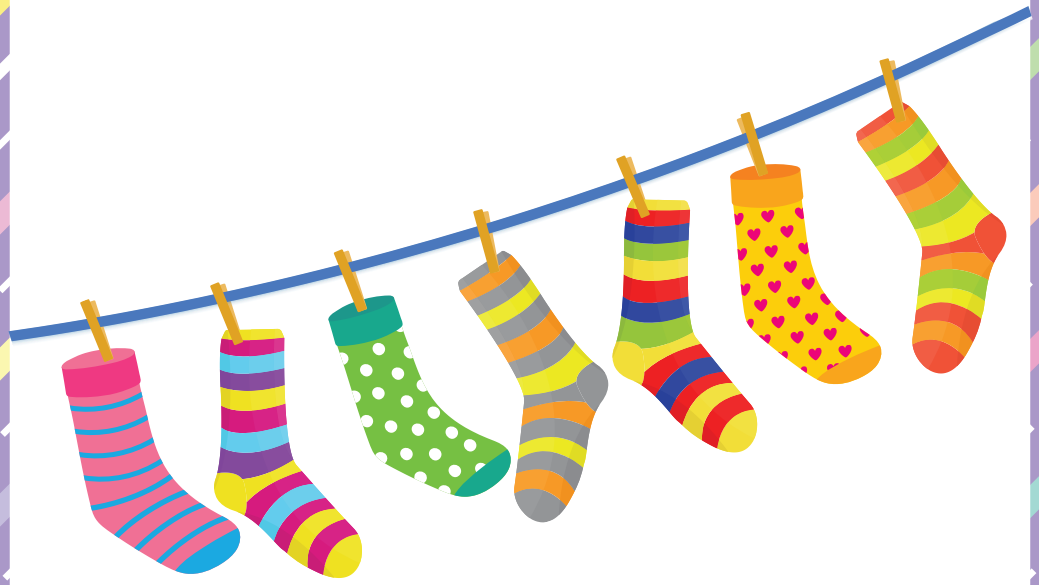

CONTE A QUANTIDADE DE MEIAS
E ESCREVA O NÚMERO NO QUADRADO.

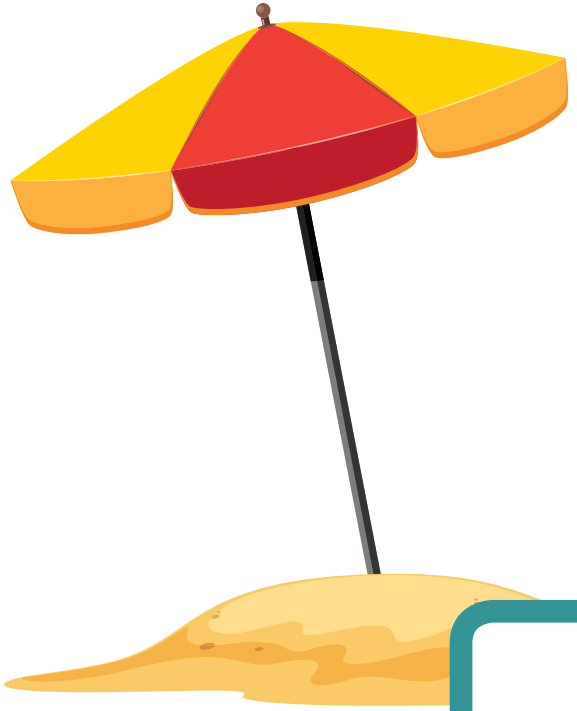

CONTE A QUANTIDADE DE GUARDA-SOL
E ESCREVA O NÚMERO NO QUADRADO.

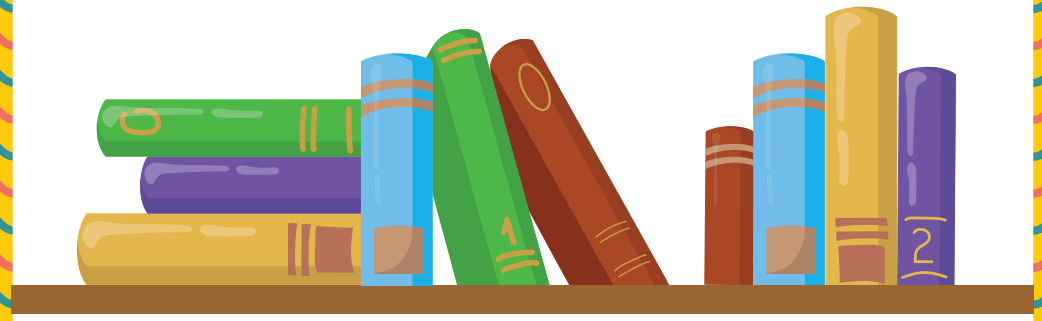

CONTE A QUANTIDADE DE LIVROS
E ESCREVA O NÚMERO NO QUADRADO.

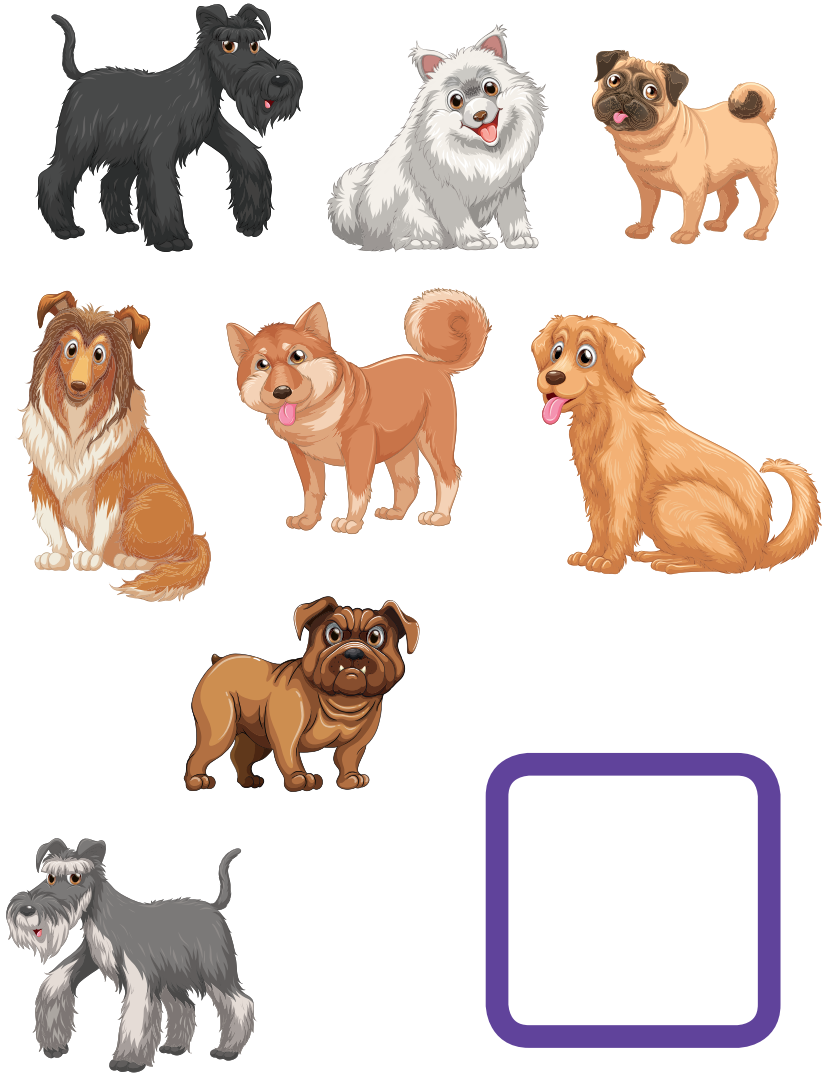

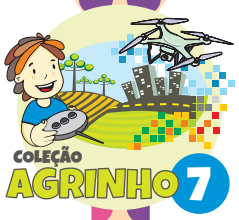

CONTE A QUANTIDADE DE CACHORROS
E ESCREVA O NÚMERO NO QUADRADO.

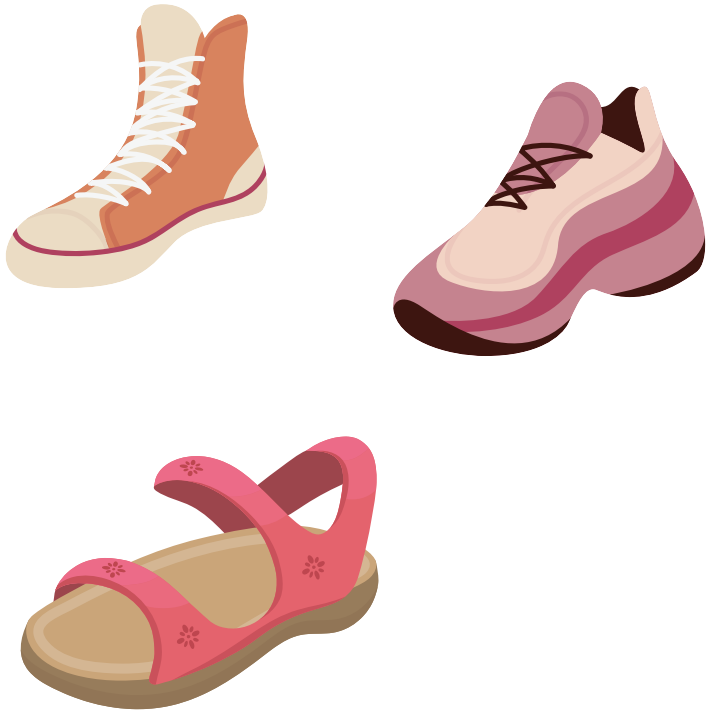

CONTE A QUANTIDADE DE CALÇADOS
E ESCREVA O NÚMERO NO QUADRADO.

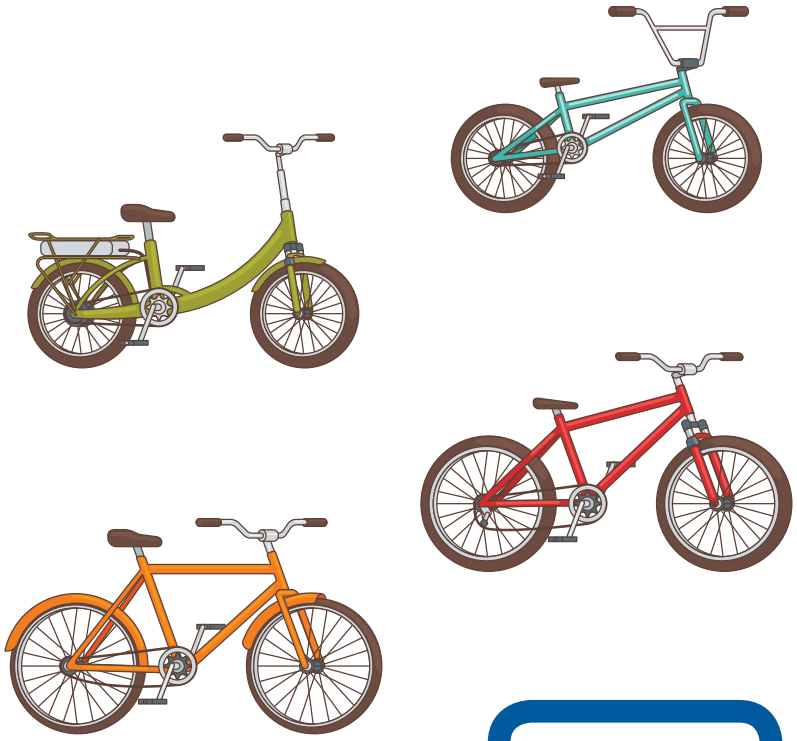

CONTE A QUANTIDADE DE BICICLETAS
E ESCREVA O NÚMERO NO QUADRADO.

COLEÇÃO AGRINHO 7

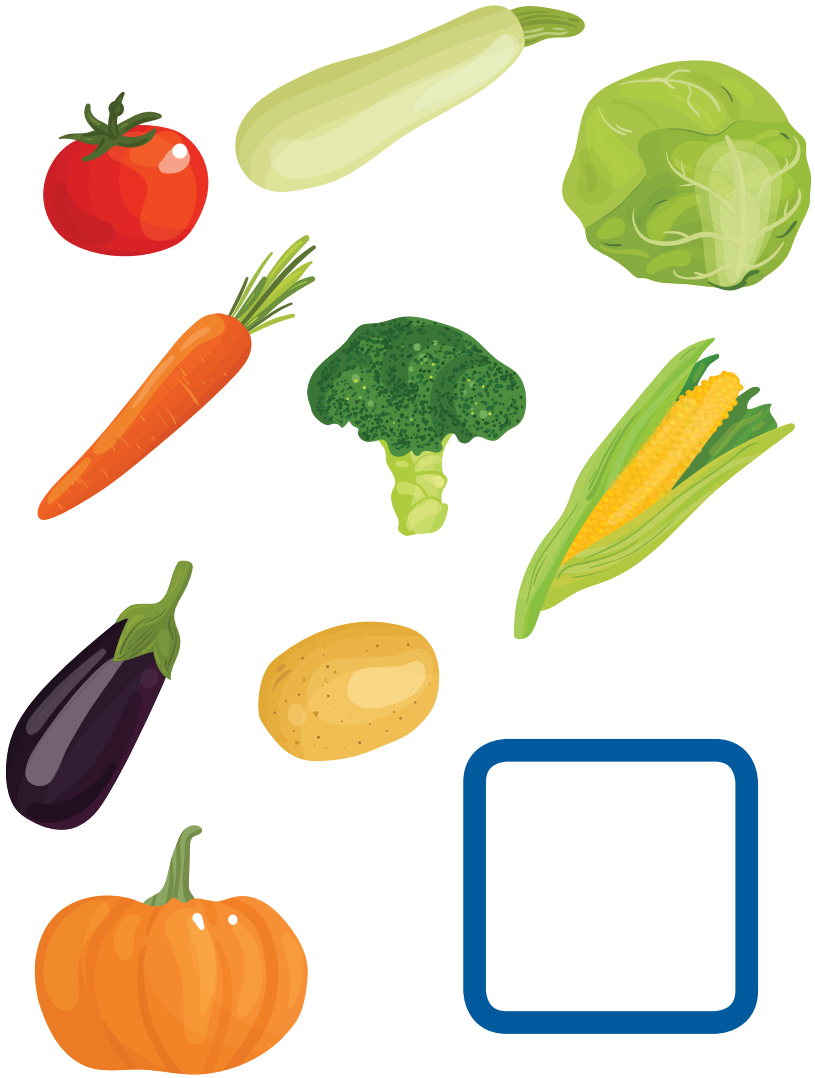

CONTE A QUANTIDADE DE VEGETAIS
E ESCREVA O NÚMERO NO QUADRADO.

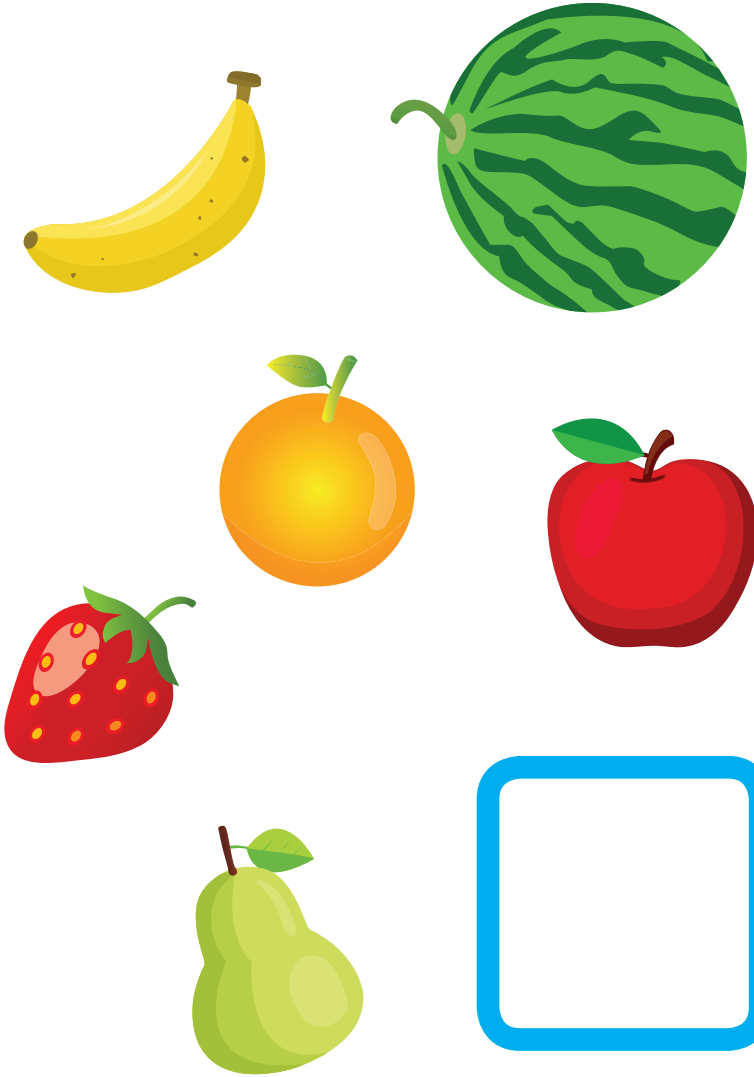

CONTE A QUANTIDADE DE FRUTAS
E ESCREVA O NÚMERO NO QUADRADO.

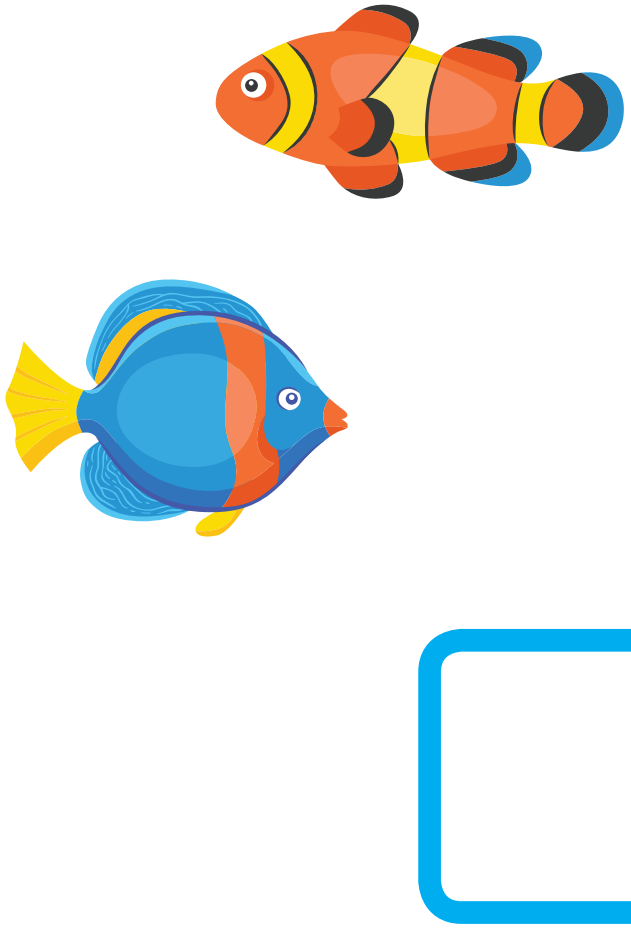

CONTE A QUANTIDADE DE PEIXES
E ESCREVA O NÚMERO NO QUADRADO.

COLEÇÃO AGRINHO 7

MARQUE O QUADRADO QUE TEM MAIS CASAS DENTRO.

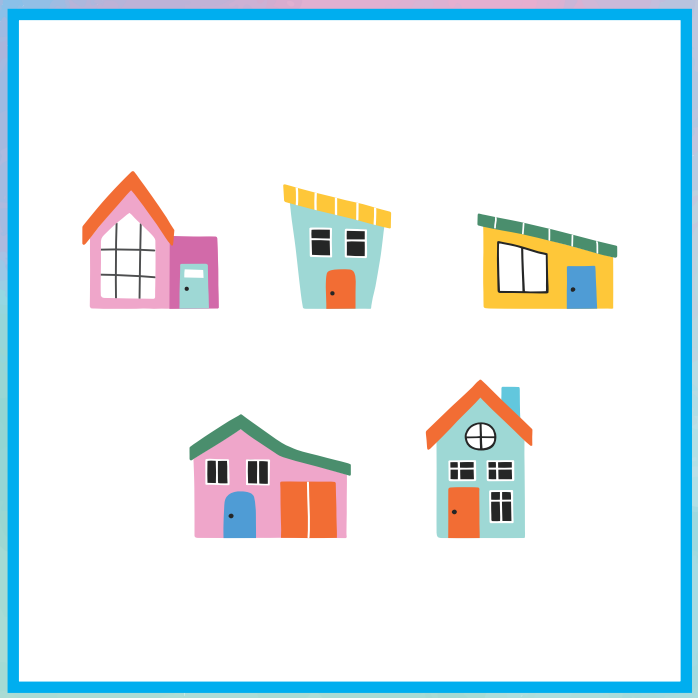

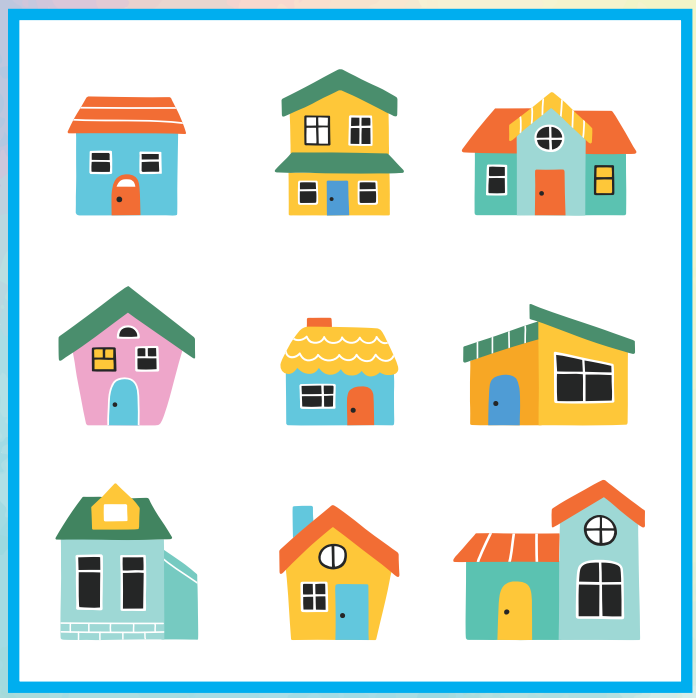

MARQUE O CÍRCULO QUE TEM MENOS CARROS DENTRO.

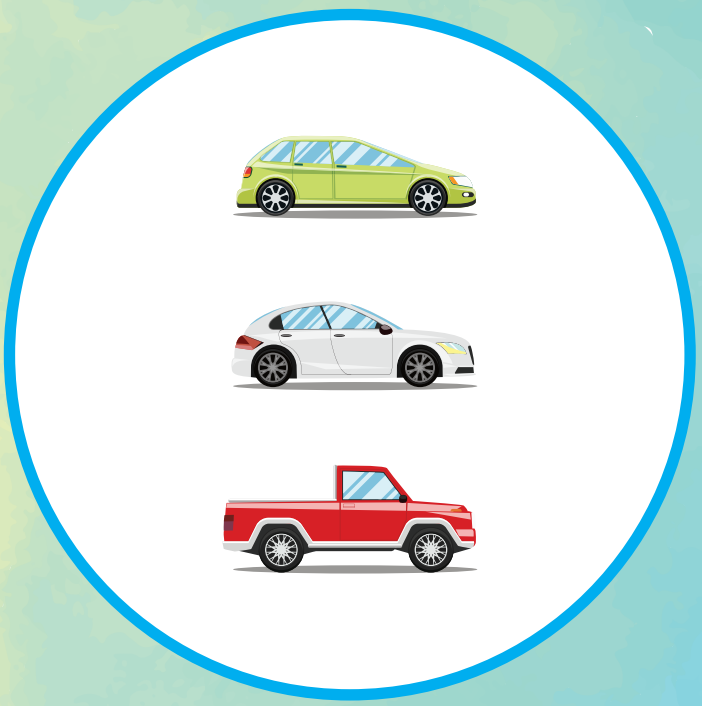

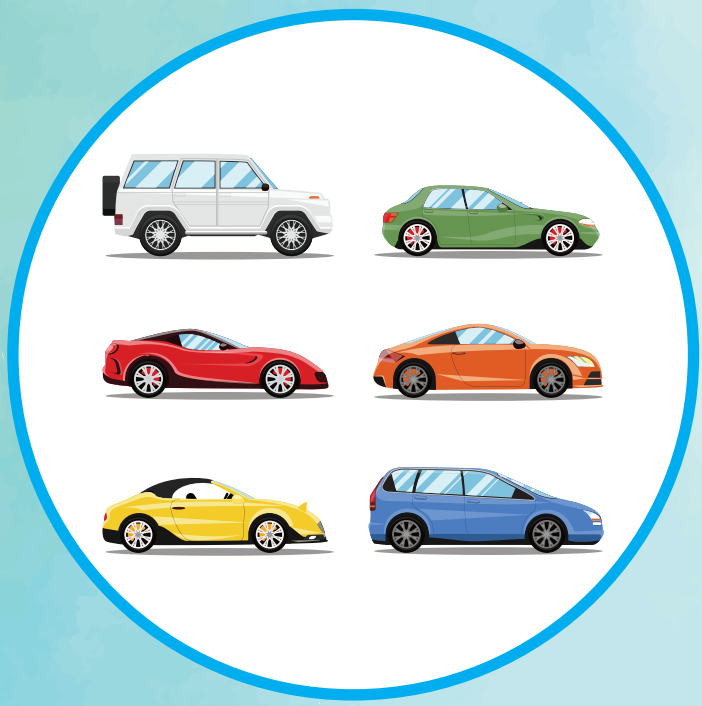

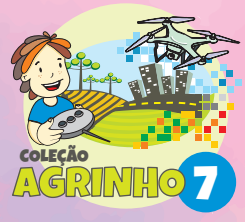

MARQUE O QUADRADO QUE TEM MENOS PÁSSAROS DENTRO.

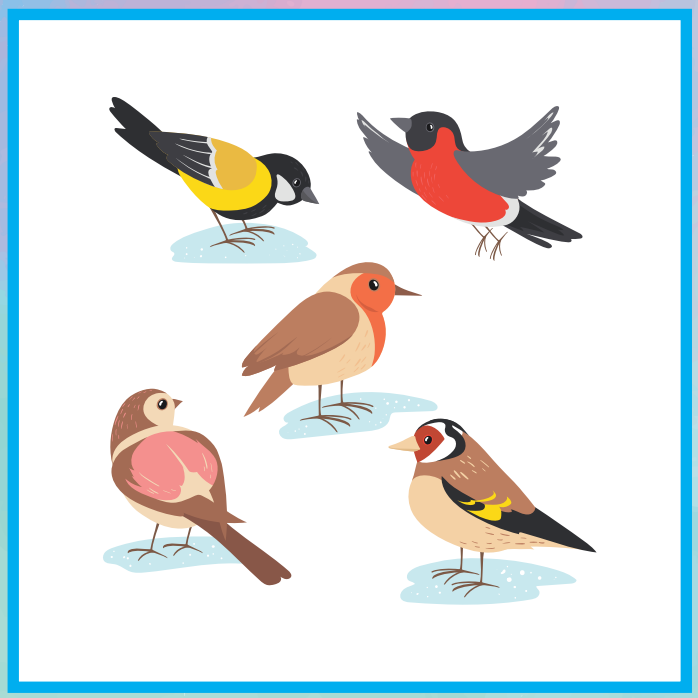

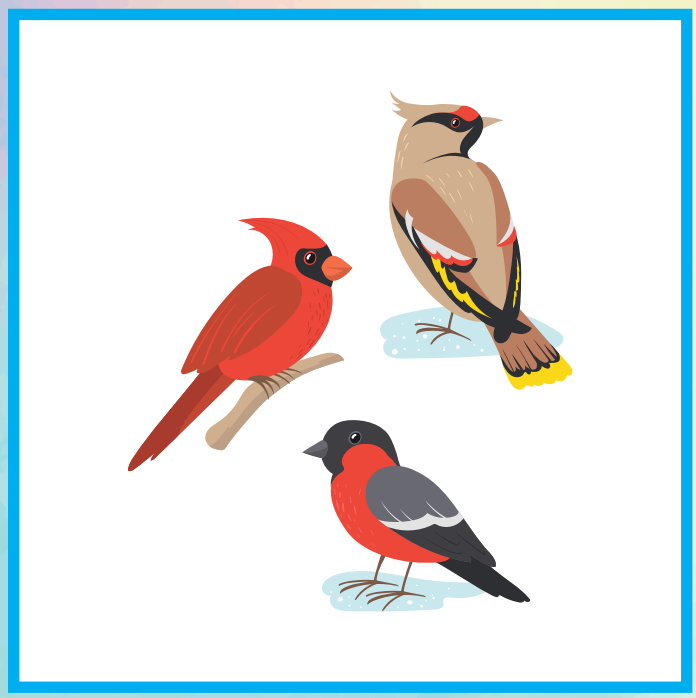

MARQUE O CÍRCULO QUE TEM MAIS BOLAS DENTRO.

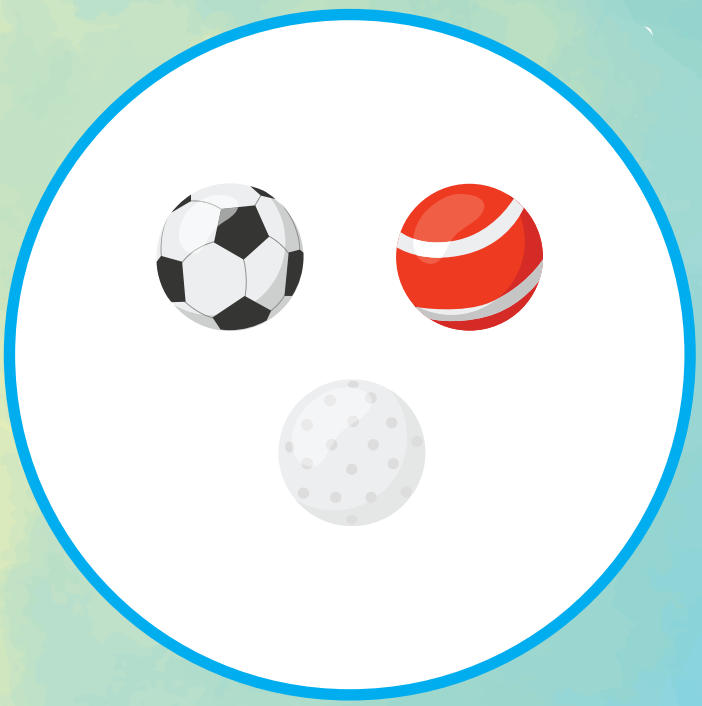

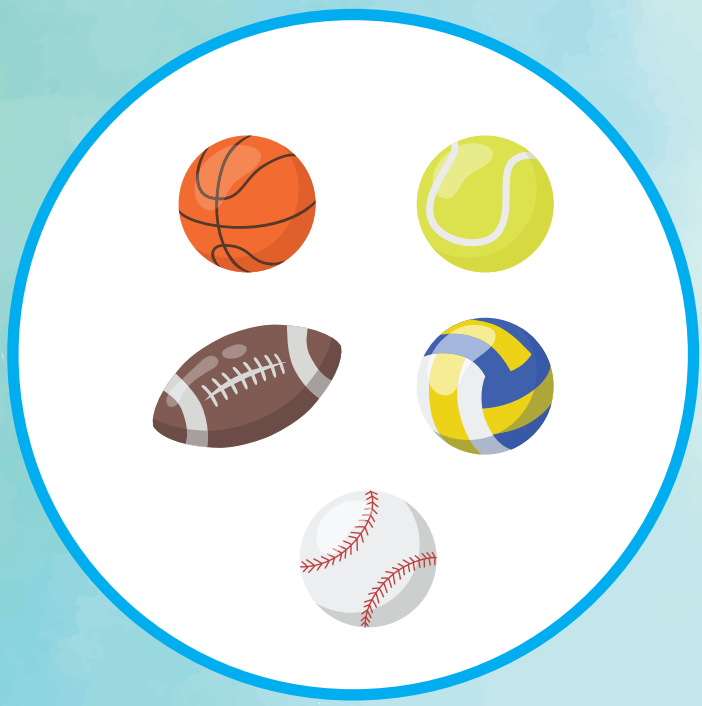

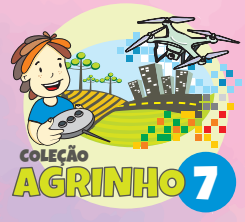

MARQUE O TRIÂNGULO QUE TEM MUITAS FLORES DENTRO.

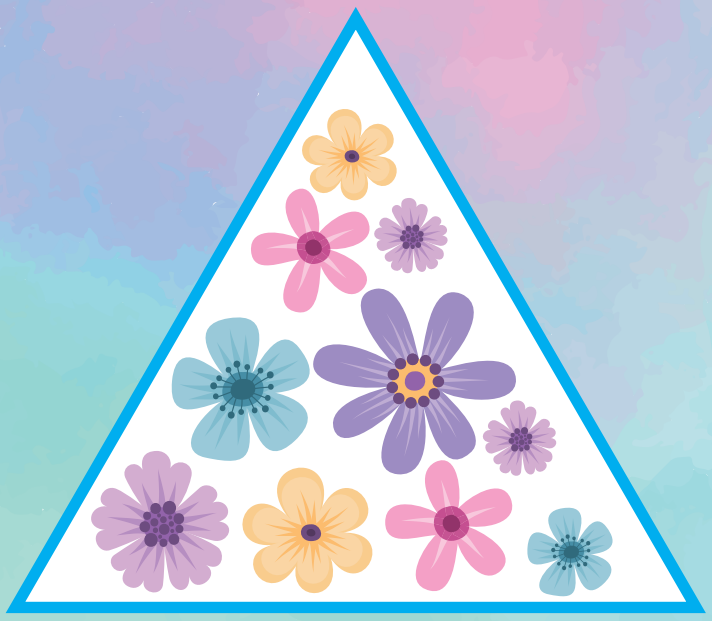

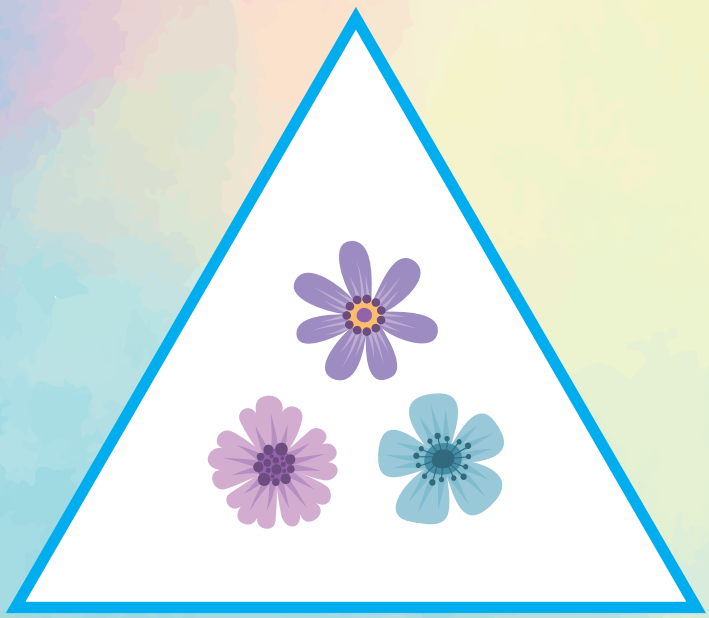

MARQUE O RETÂNGULO QUE TEM POUCAS BORBOLETAS DENTRO.

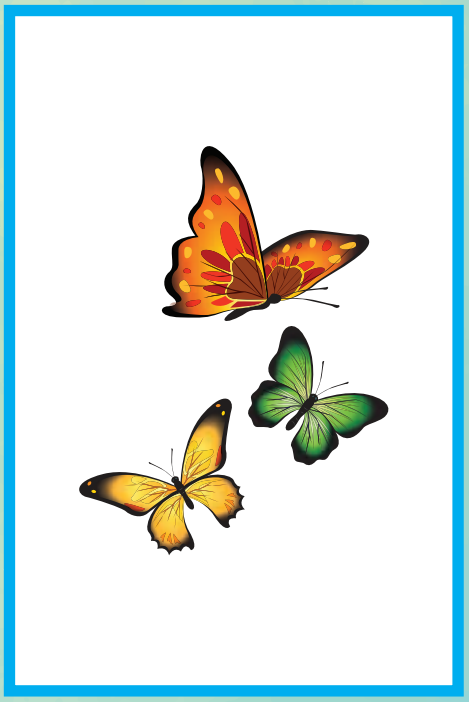

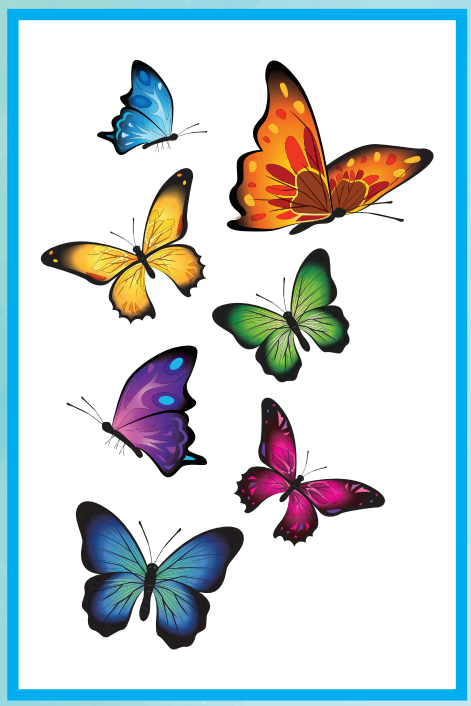

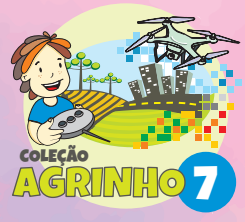

MARQUE O TRIÂNGULO QUE TEM POUCAS ESTRELAS DENTRO.

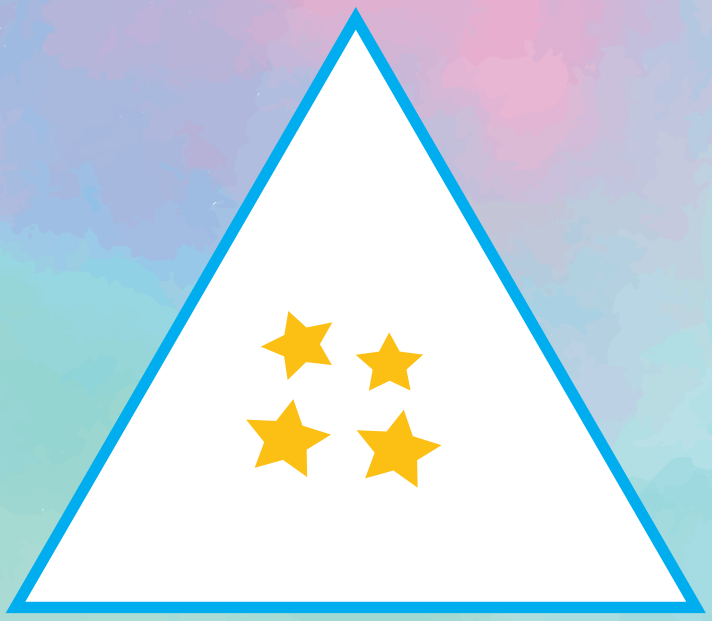

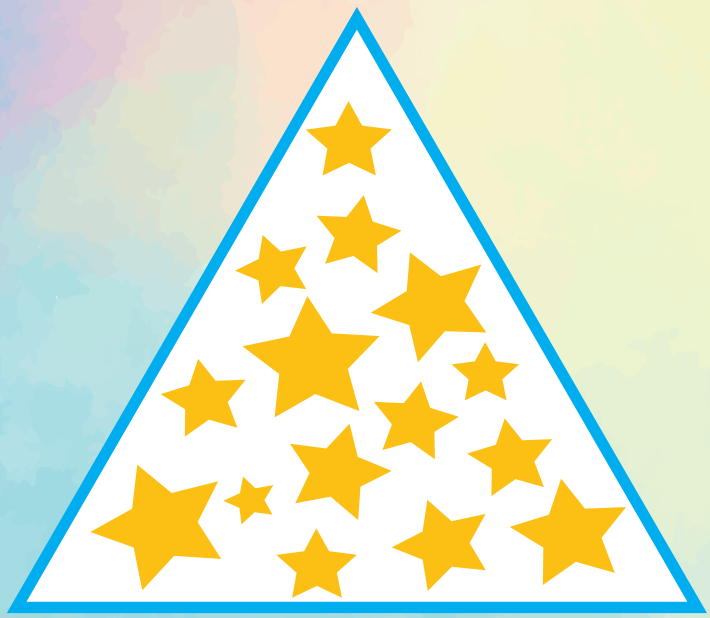

MARQUE O RETÂNGULO QUE TEM MUITAS FOLHAS DENTRO.

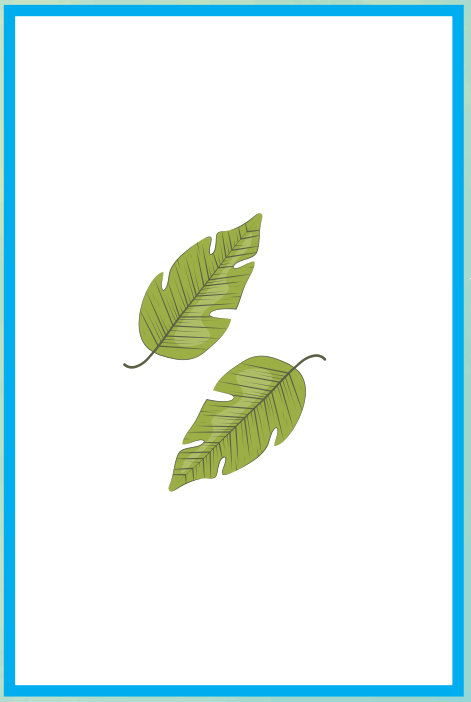

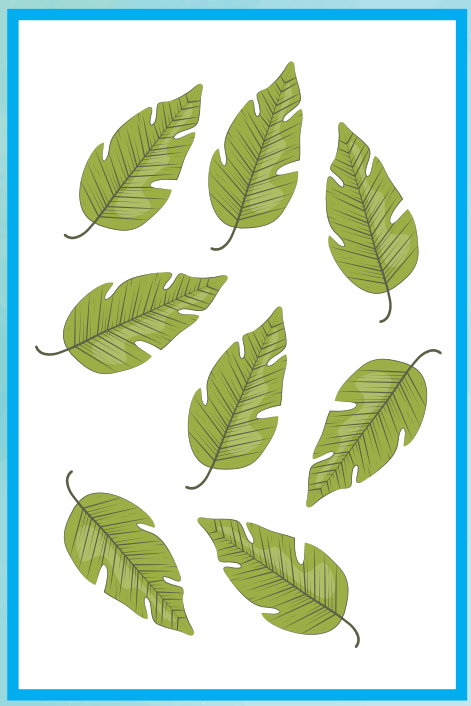

MARQUE O LOSANGO QUE TEM A BONECA MAIOR DENTRO.

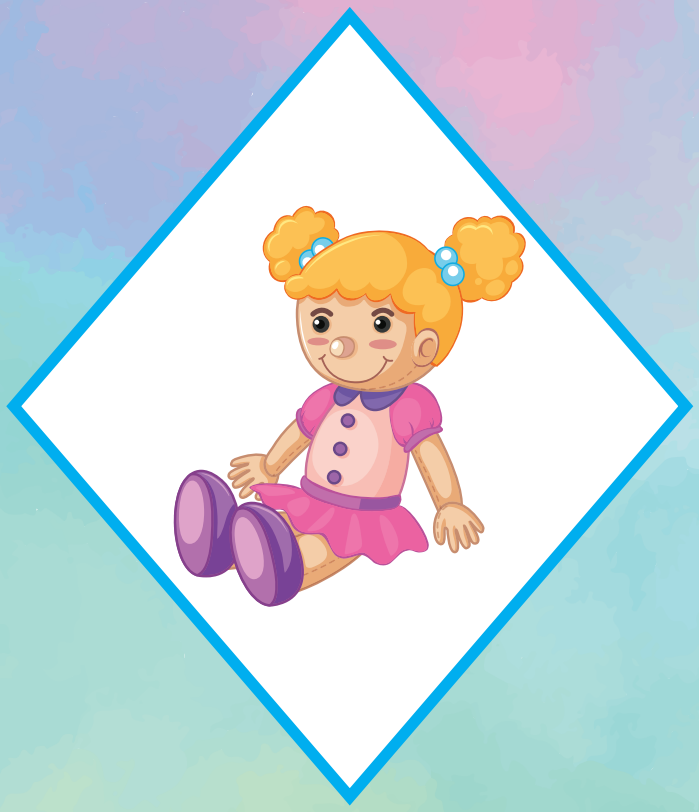

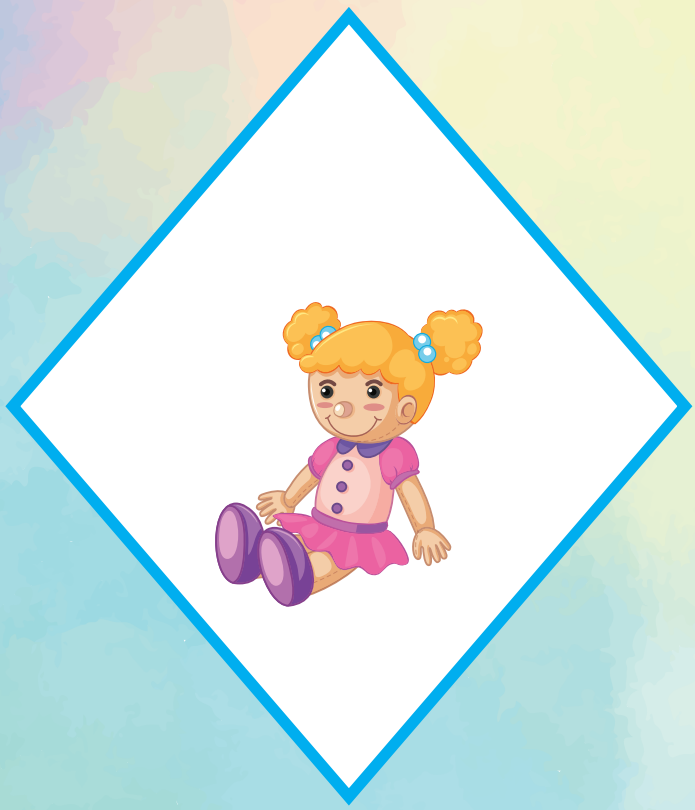

MARQUE O RETÂNGULO QUE TEM O ROBÔ MENOR DENTRO.

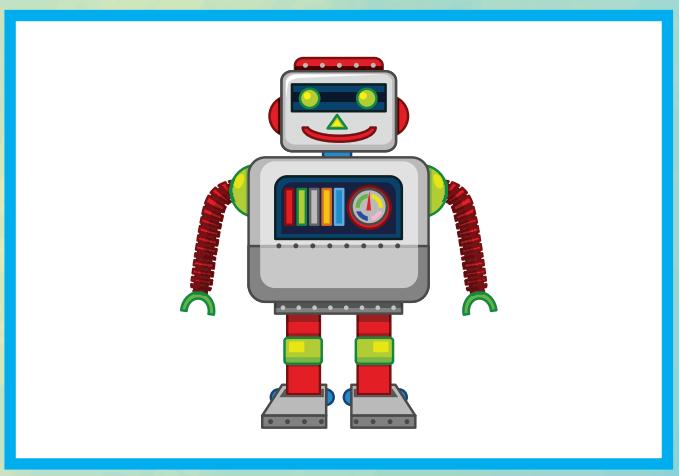

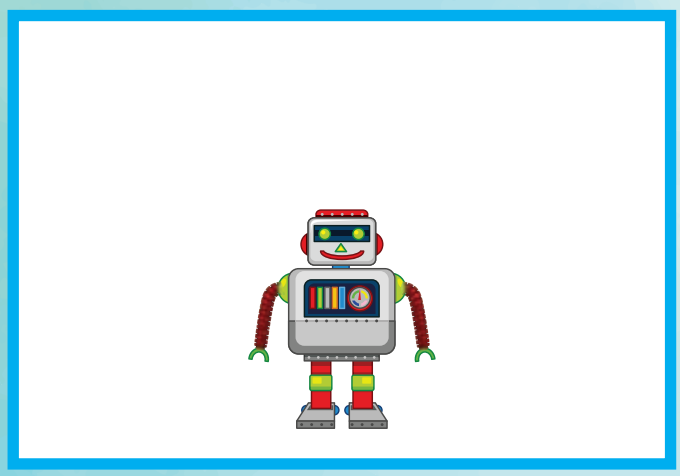

COLEÇÃO AGRINHO 7

MARQUE O LOSANGO QUE TEM O DINOSSAURO MENOR DENTRO.

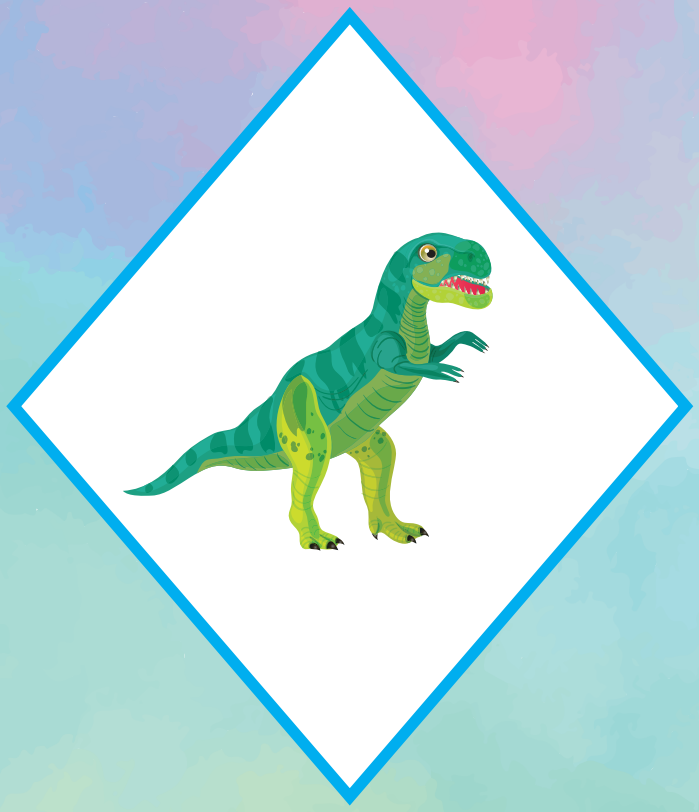

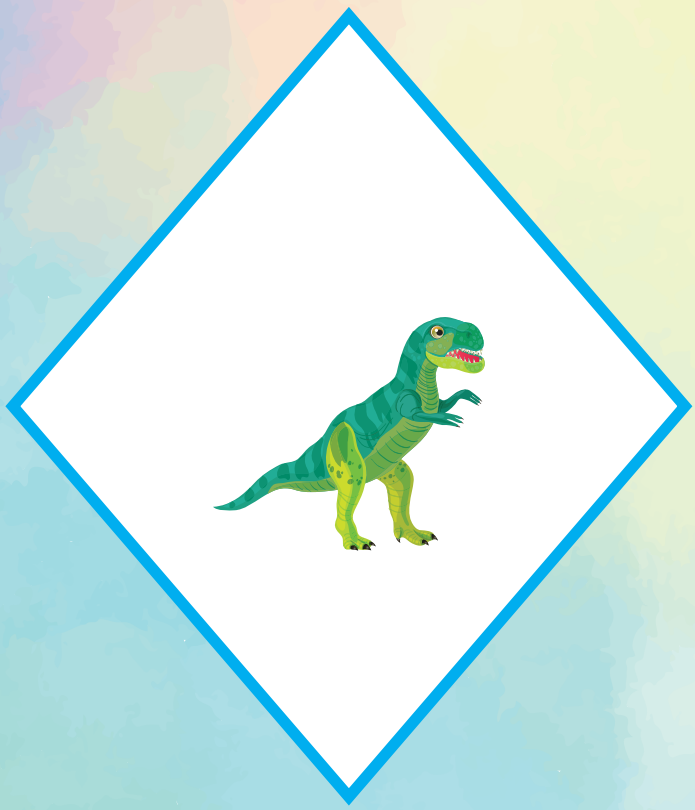

MARQUE O RETÂNGULO QUE TEM O URSO MAIOR DENTRO.

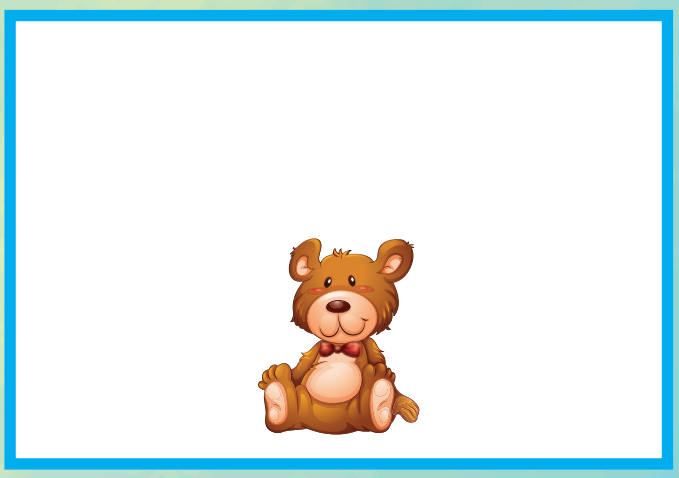

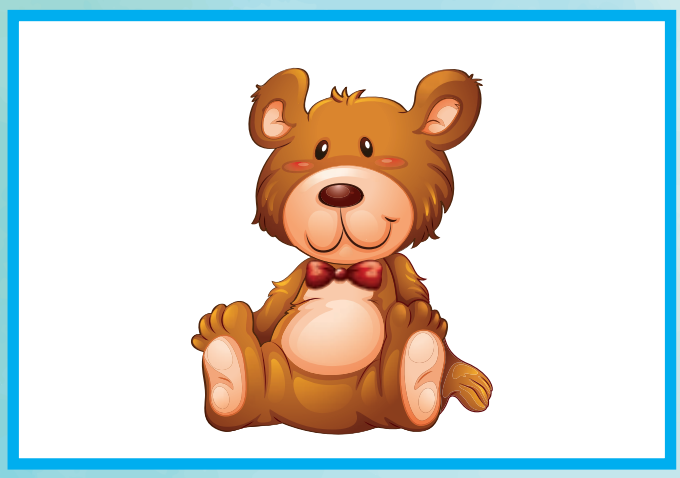

FAÇA UM CÍRCULO EM VOLTA DO OBJETO QUE ESTÁ EMBAIXO DA MESA.

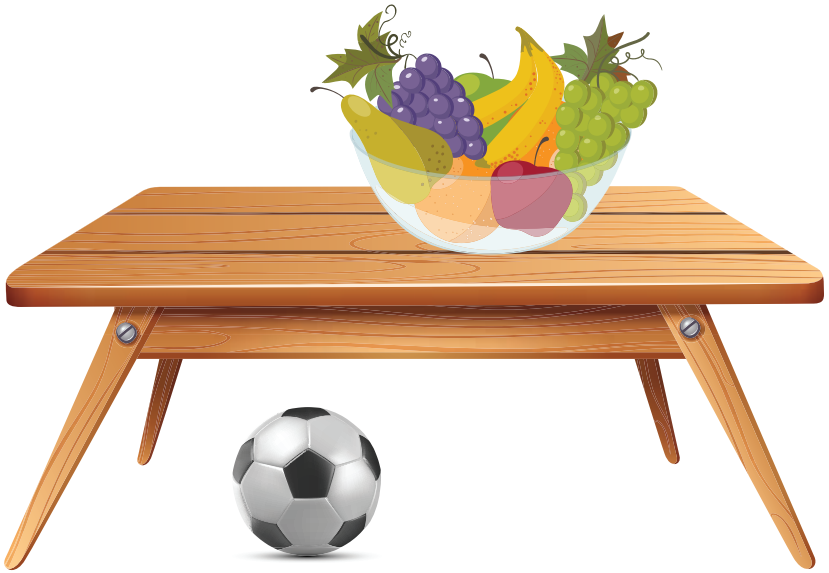

FAÇA UM CÍRCULO EM VOLTA DO OBJETO QUE ESTÁ EM CIMA DA MESA.

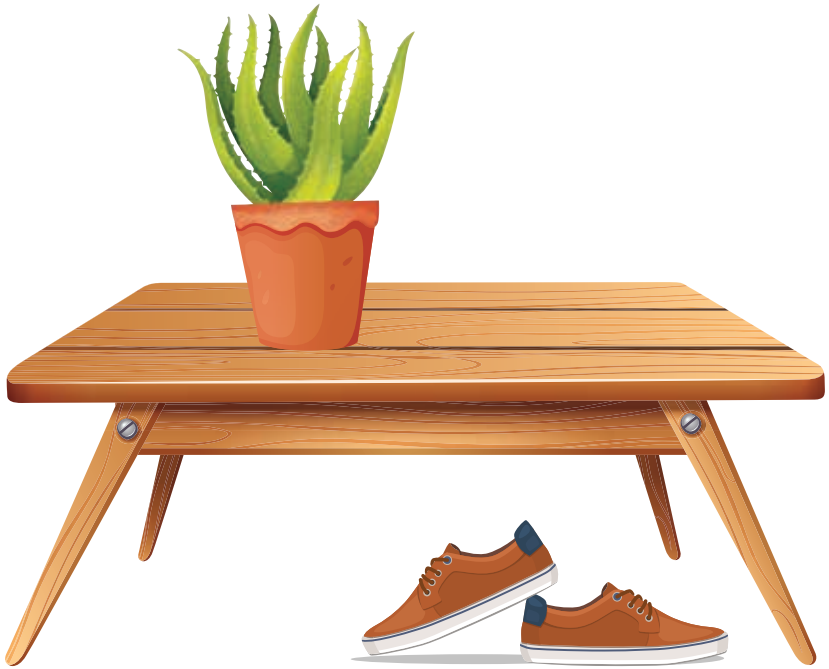

FAÇA UM CÍRCULO EM VOLTA DO GATO QUE ESTÁ EM CIMA DO SOFÁ.

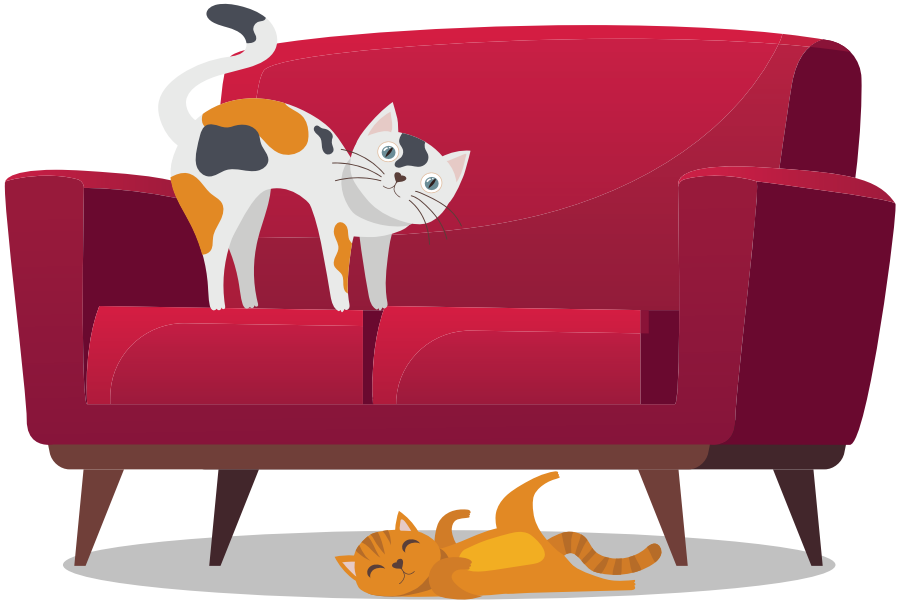

FAÇA UM CÍRCULO EM VOLTA DO CACHORRO QUE ESTÁ EMBAIXO DO SOFÁ.

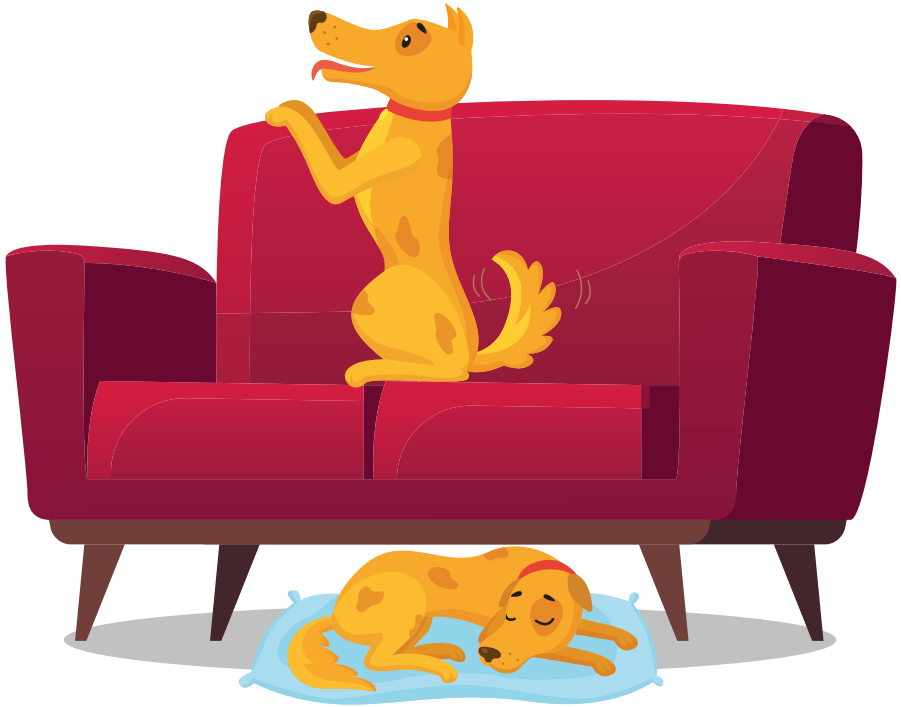

FAÇA UM CÍRCULO EM VOLTA DOS OBJETOS QUE ESTÃO DENTRO DO ARMÁRIO.

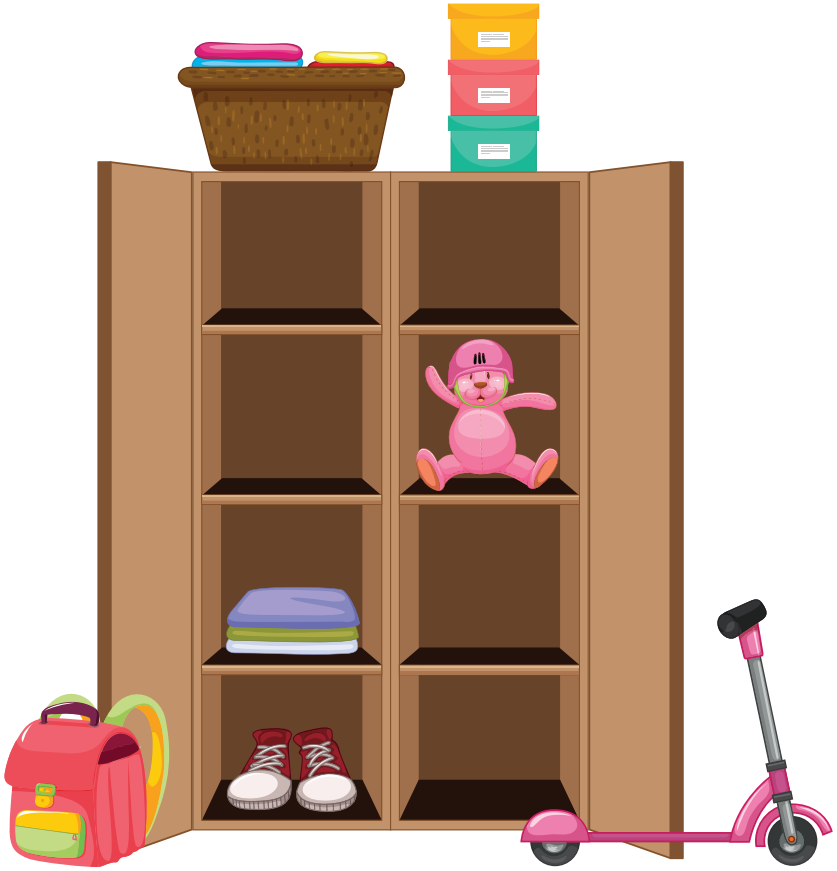

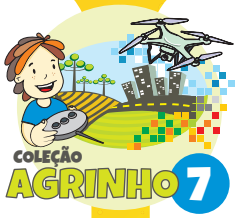

FAÇA UM CÍRCULO EM VOLTA DOS OBJETOS QUE ESTÃO FORA DO ARMÁRIO.

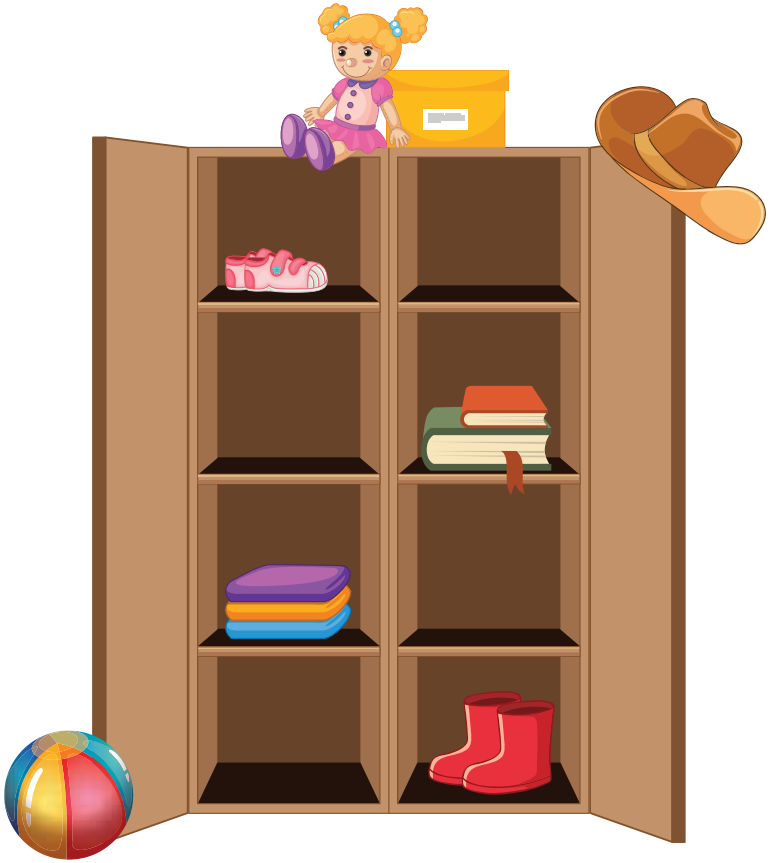

PINTE O ANIMAL QUE É DIFERENTE.

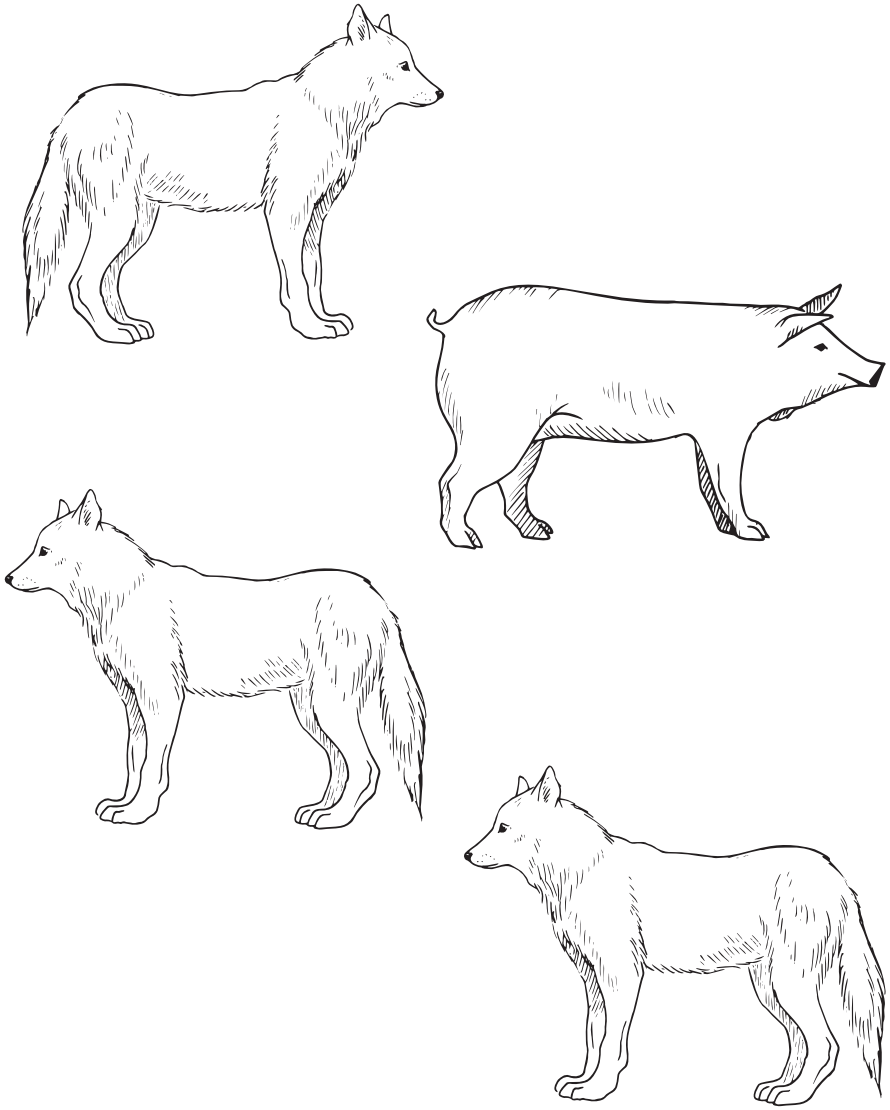

PINTE O PÁSSARO QUE É DIFERENTE.

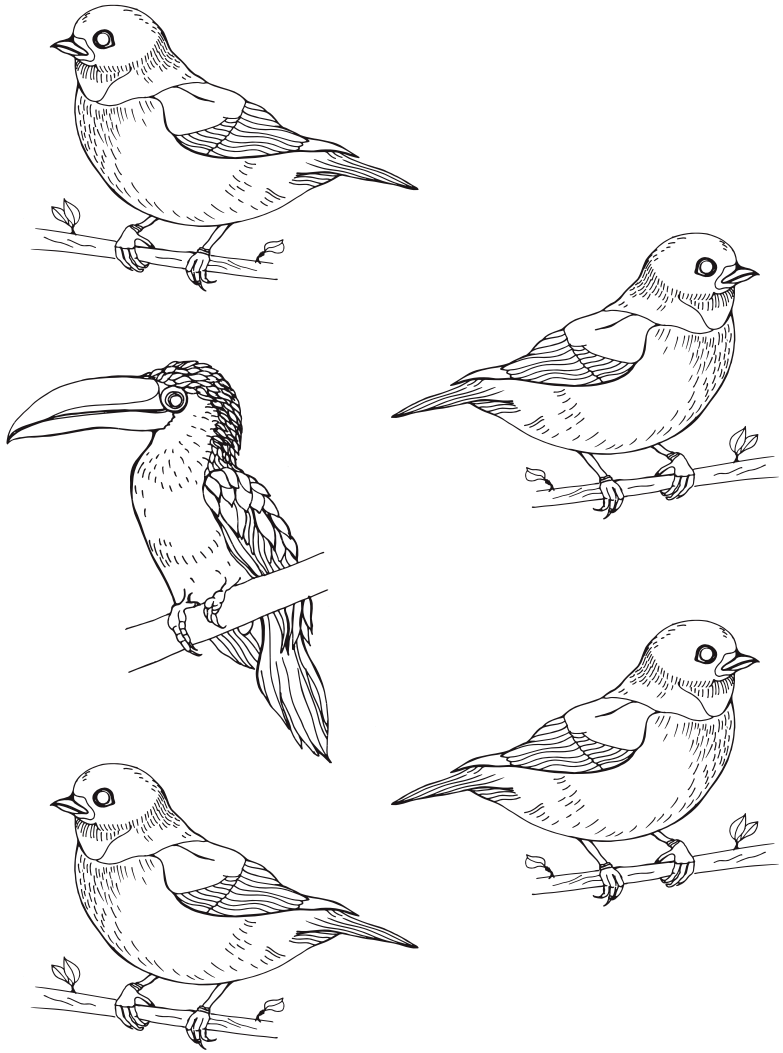

PINTE O ANIMAL QUE É DIFERENTE.

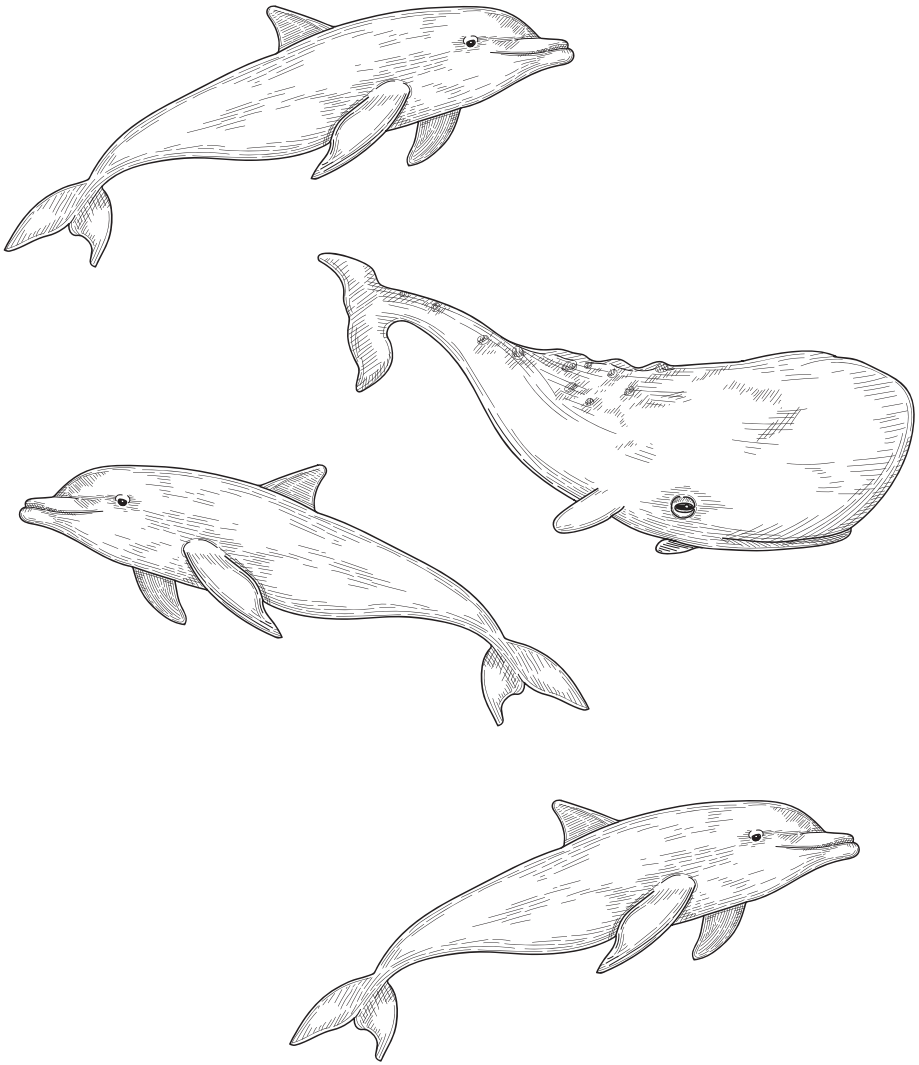

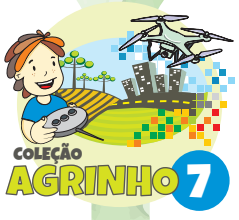

PINTE O ANIMAL QUE É DIFERENTE.

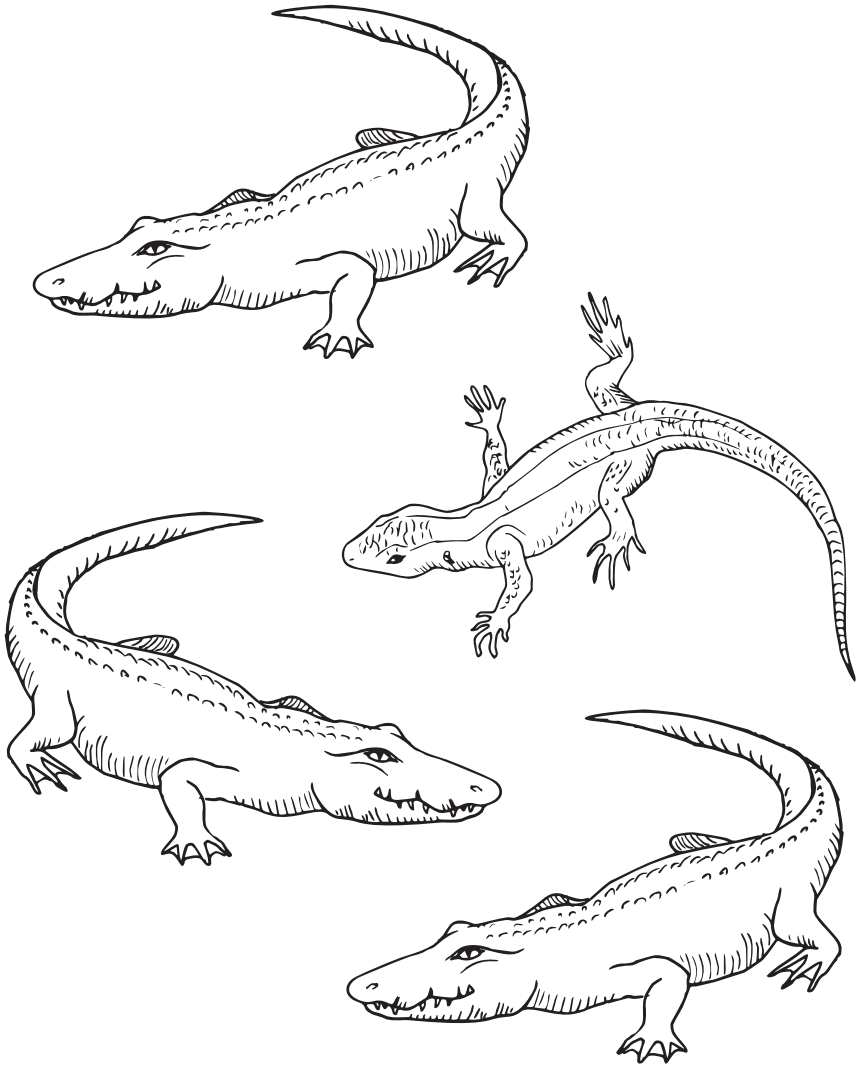

PINTE OS INSETOS QUE SÃO IGUAIS AOS OUTROS.

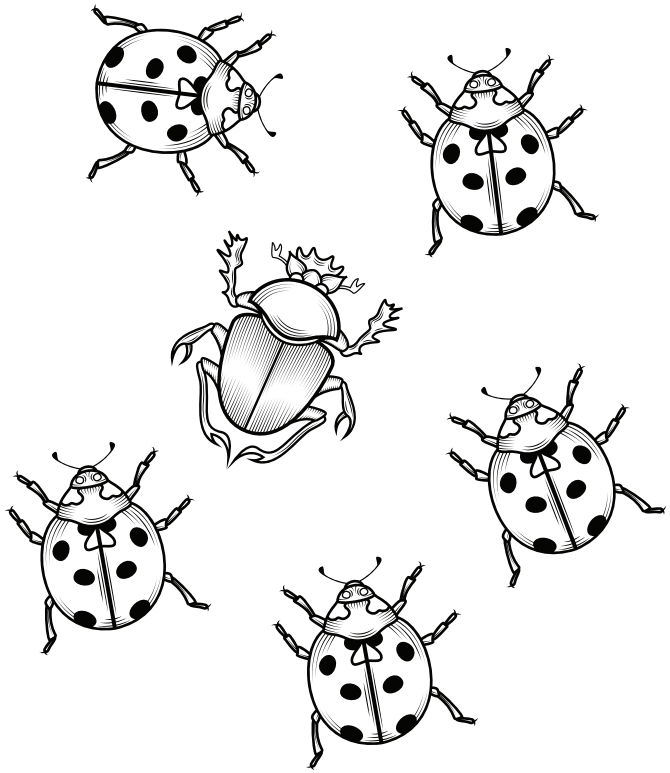

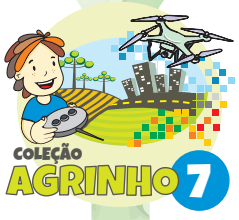

PINTE AS COBRAS QUE SÃO IGUAIS ÀS OUTRAS.

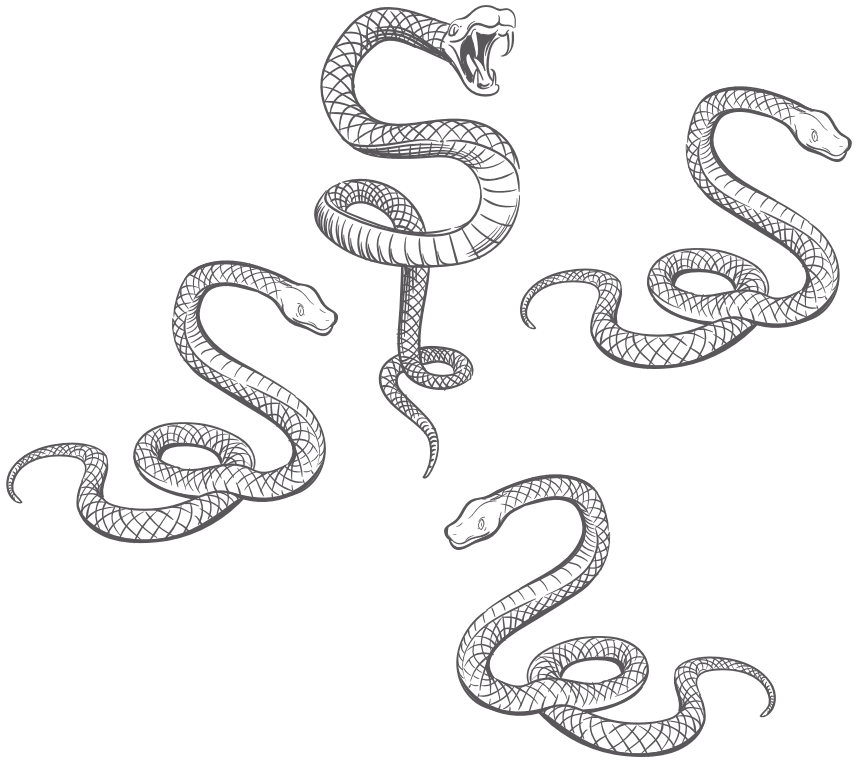

PINTE OS PEIXES QUE SÃO IGUAIS AOS OUTROS.

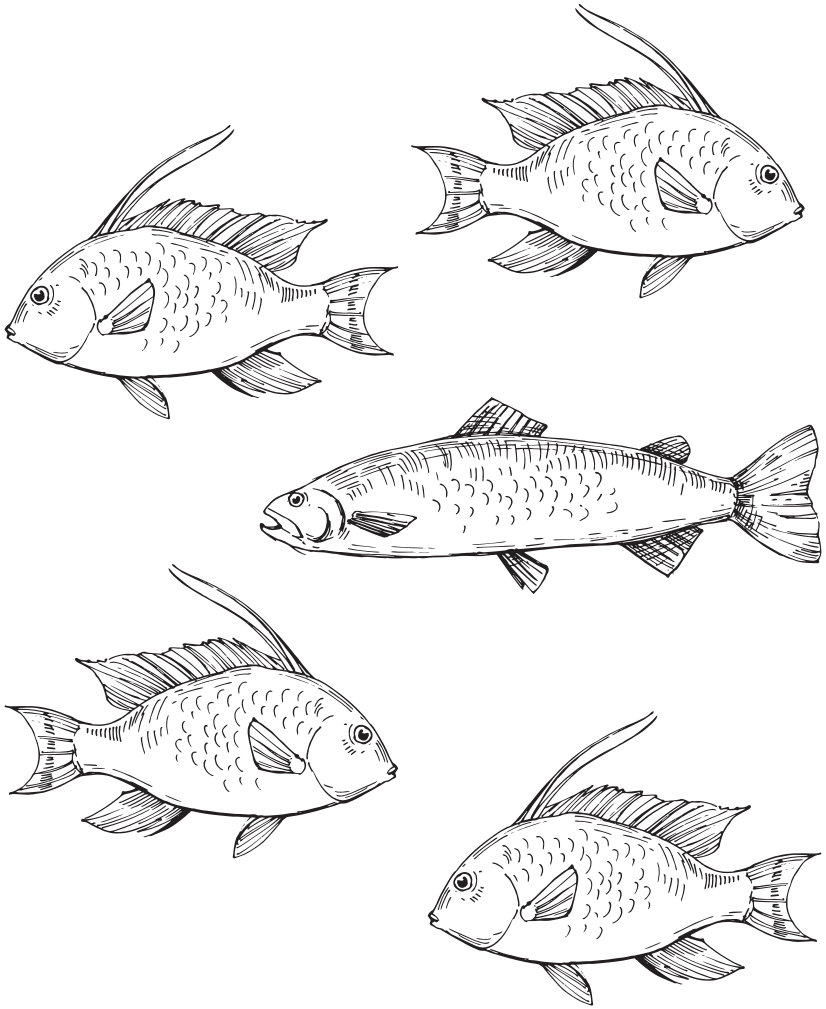

PINTE OS SAPOS QUE SÃO IGUAIS AOS OUTROS.

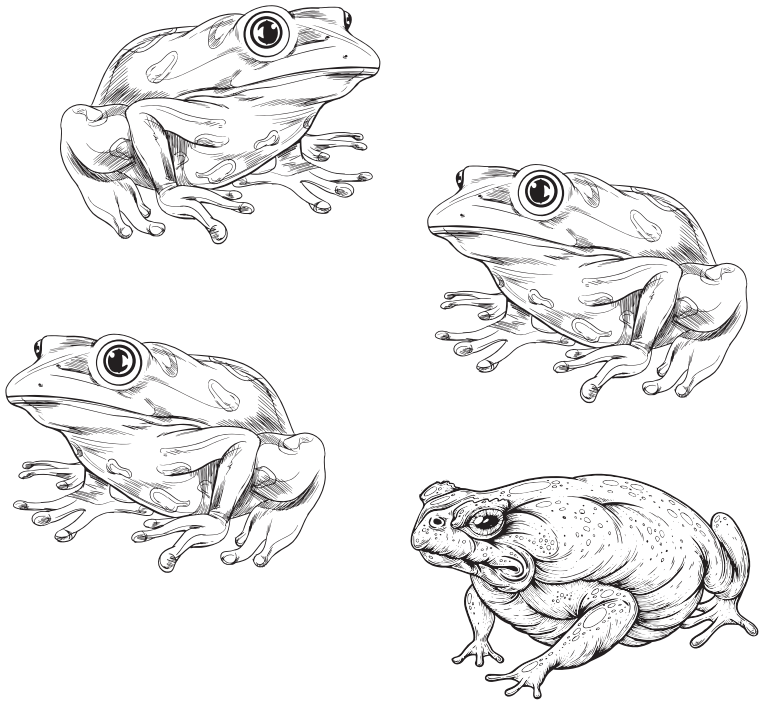

PINTE OS TRIÂNGULOS DE AZUL, OS CÍRCULOS DE AMARELO,
OS QUADRADOS DE VERMELHO E RETÂNGULOS DE VERDE.

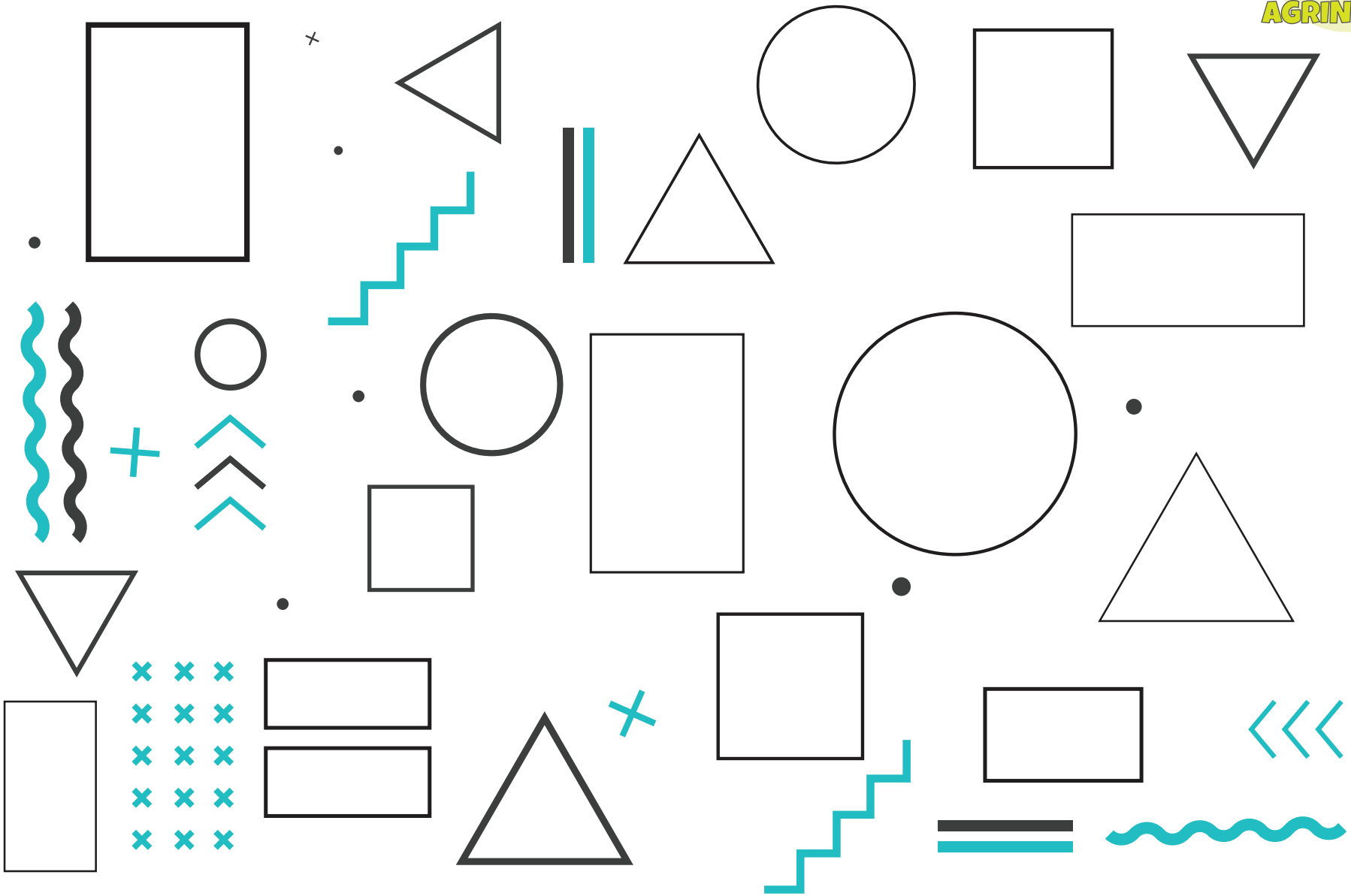

ESCREVA DENTRO DO QUADRADO O RESULTADO DA SOMA.

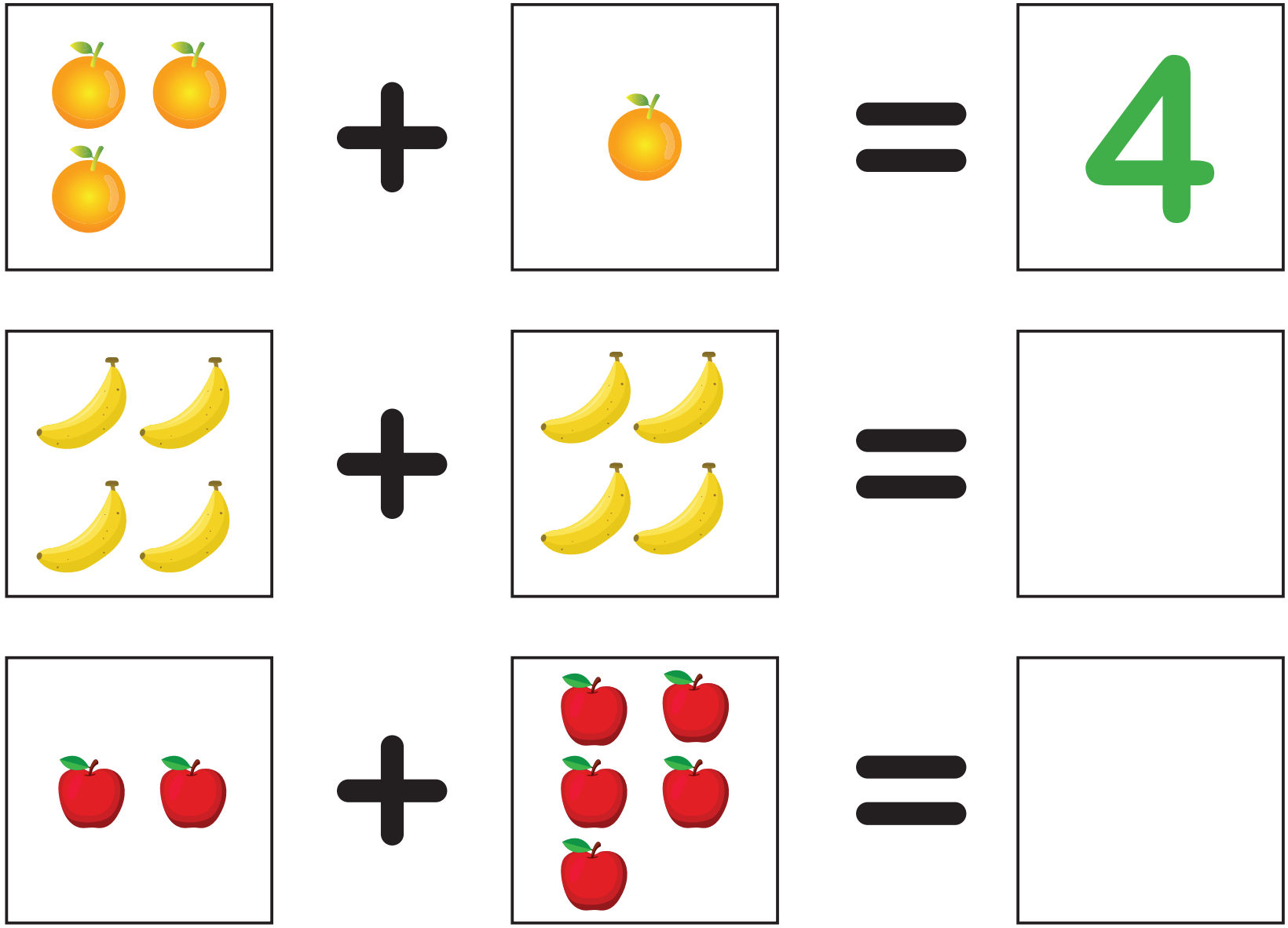

ESCREVA DENTRO DO QUADRADO O RESULTADO DA SOMA.

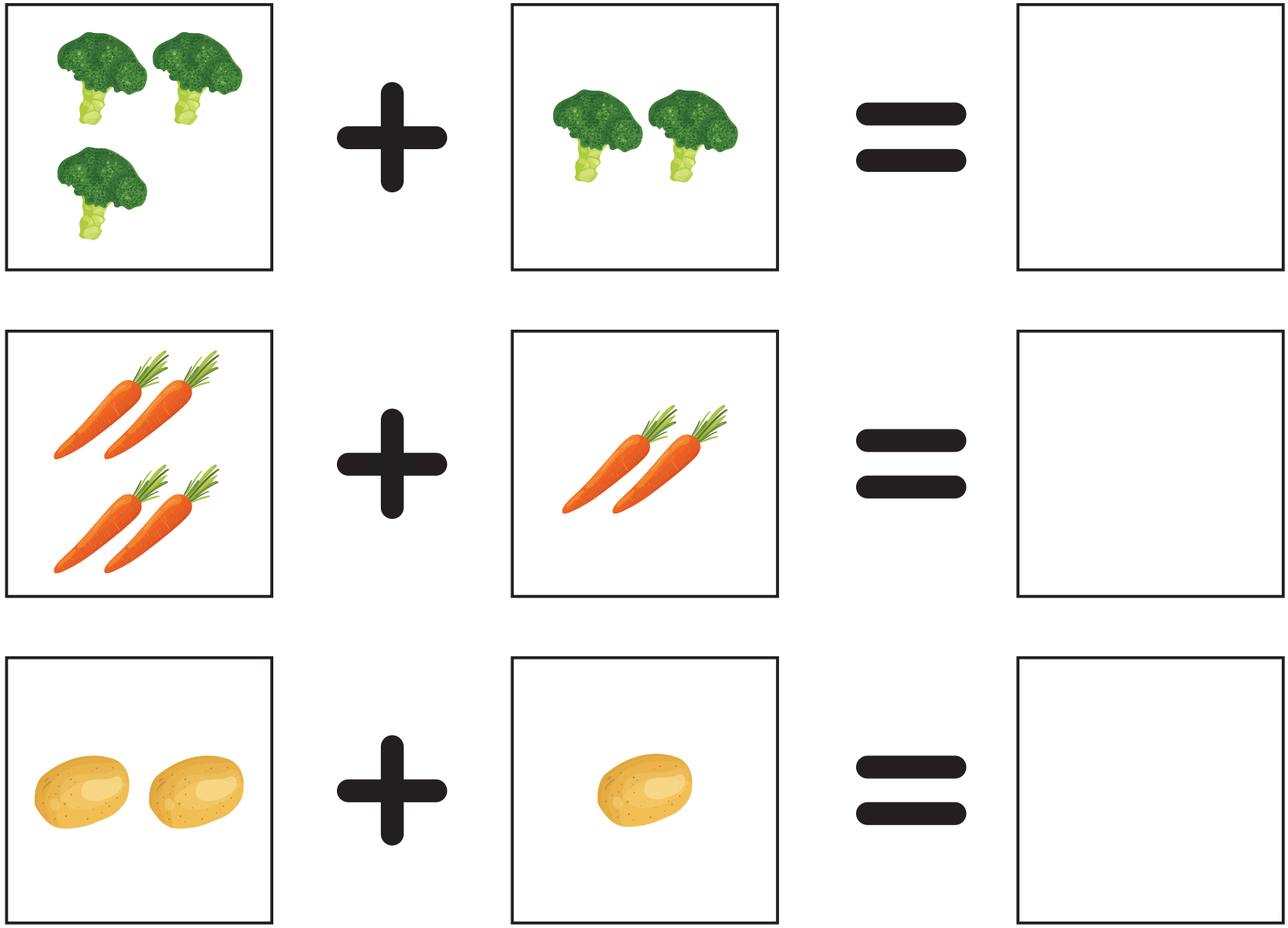

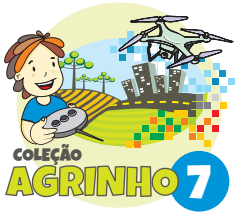

ESCREVA DENTRO DO QUADRADO O RESULTADO DA SOMA.

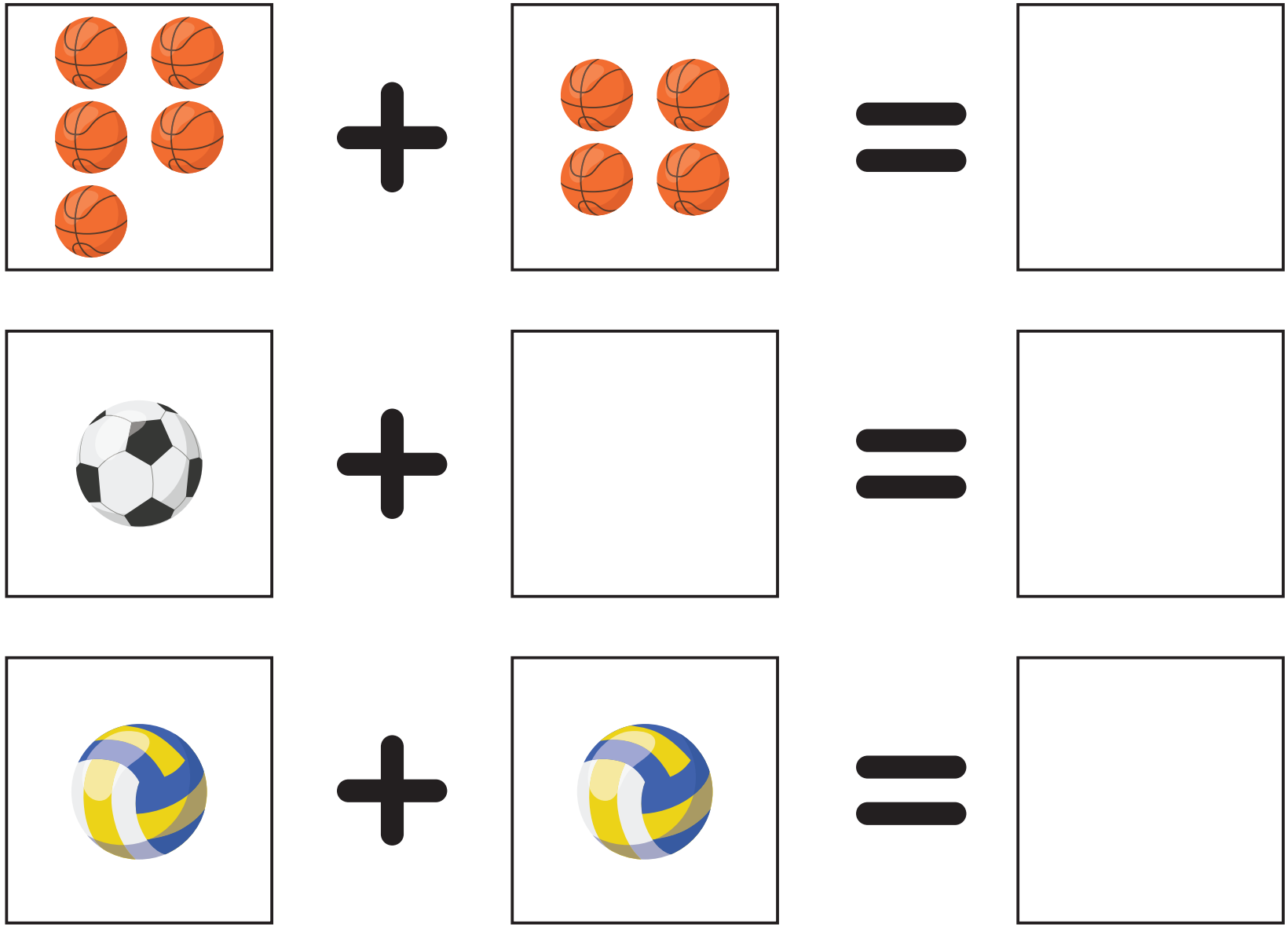

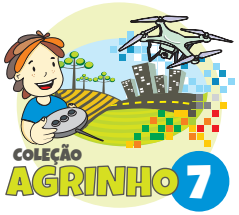

ESCREVA DENTRO DO QUADRADO O RESULTADO DA SOMA.

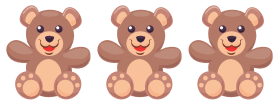

+

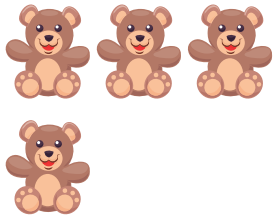

=

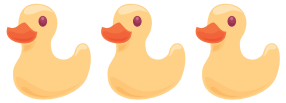

+

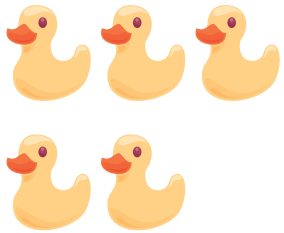

=

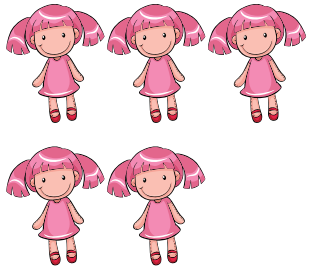

+

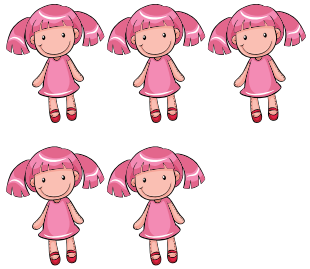

=

ESCREVA DENTRO DO QUADRADO O RESULTADO DA SUBTRAÇÃO.

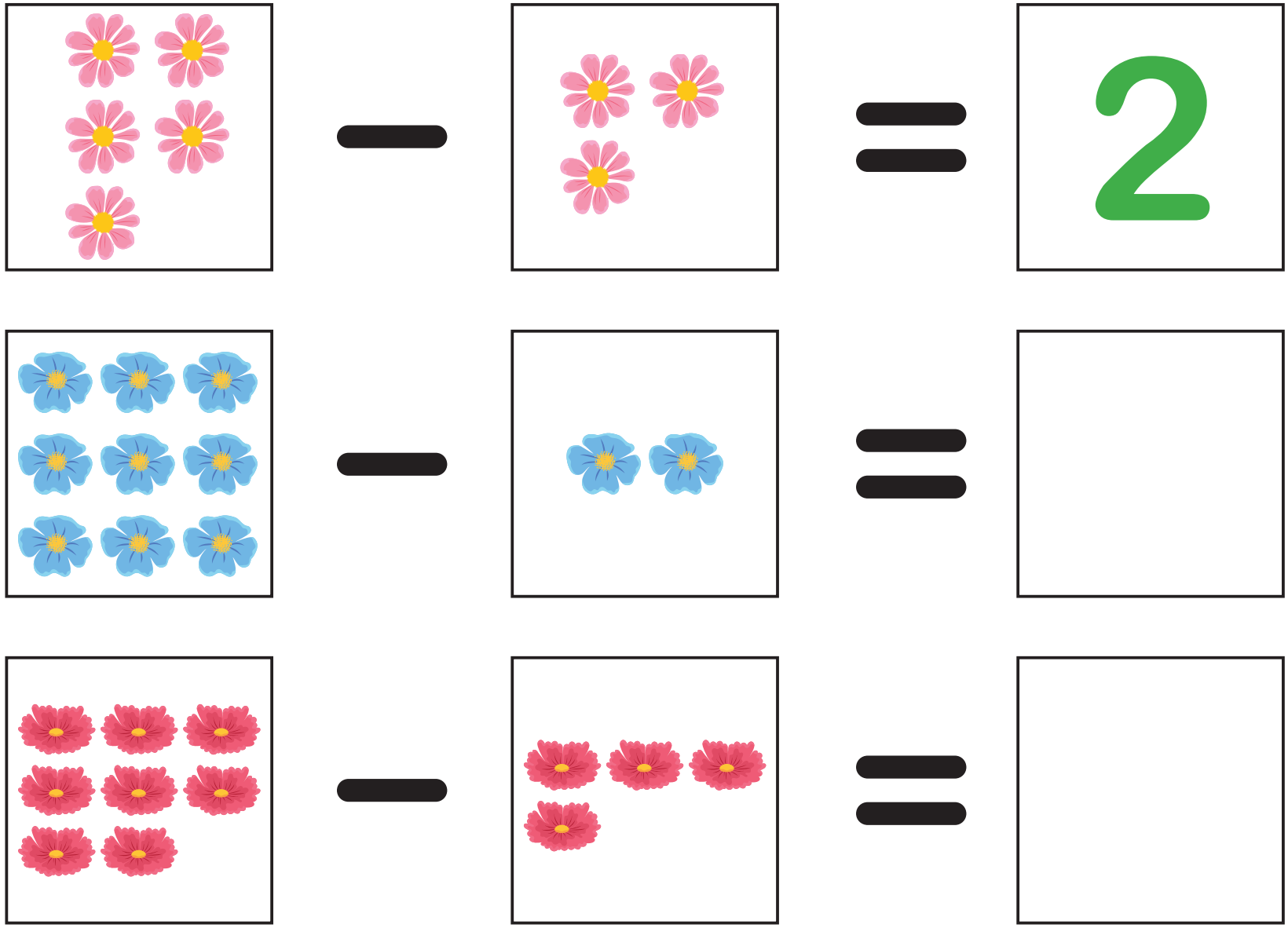

ESCREVA DENTRO DO QUADRADO O RESULTADO DA SUBTRAÇÃO.

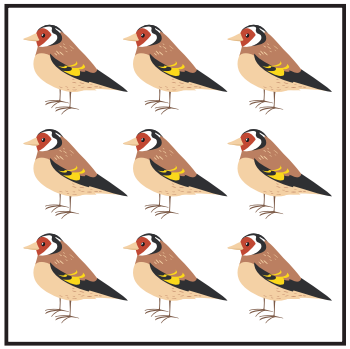

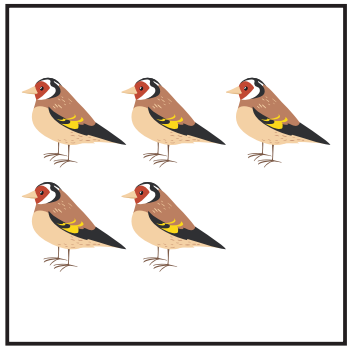

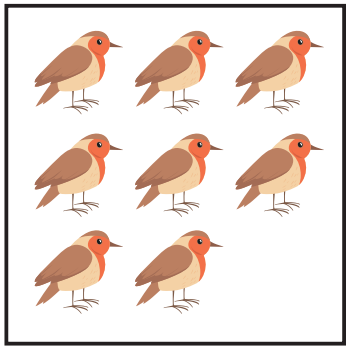

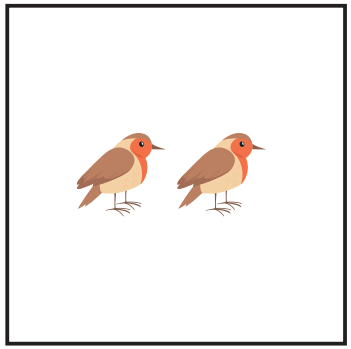

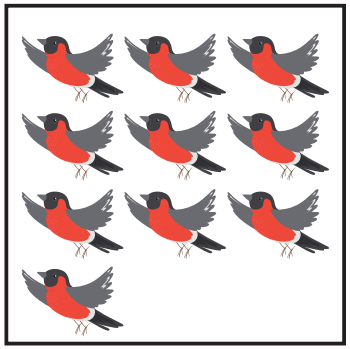

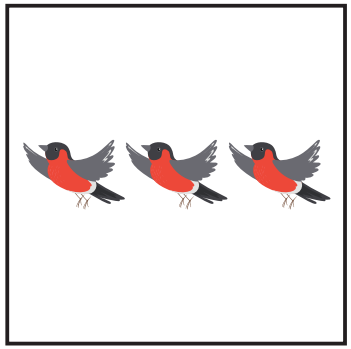

ESCREVA DENTRO DO QUADRADO O RESULTADO DA SUBTRAÇÃO.

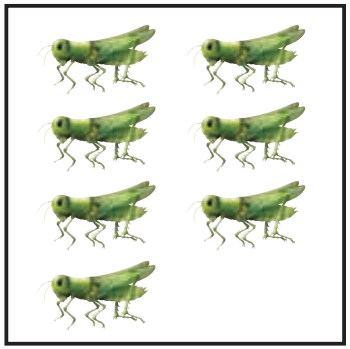

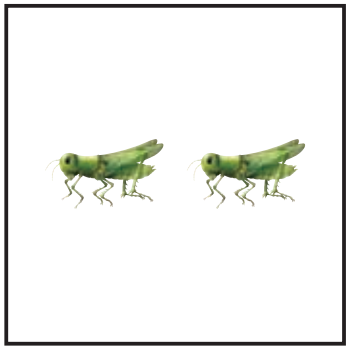

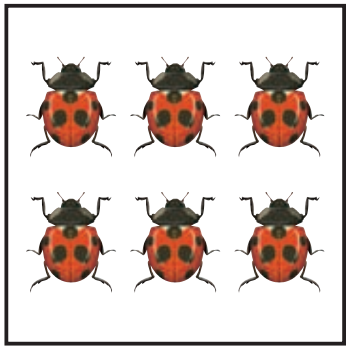

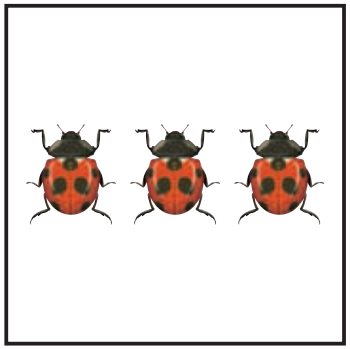

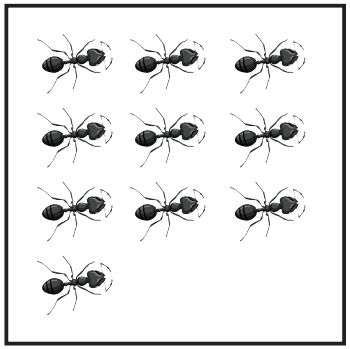

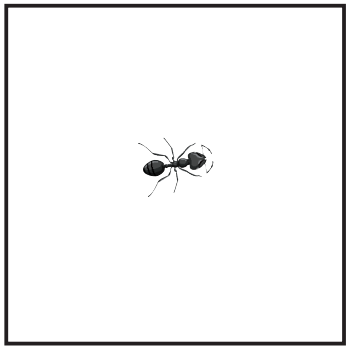

ESCREVA DENTRO DO QUADRADO O RESULTADO DA SUBTRAÇÃO.

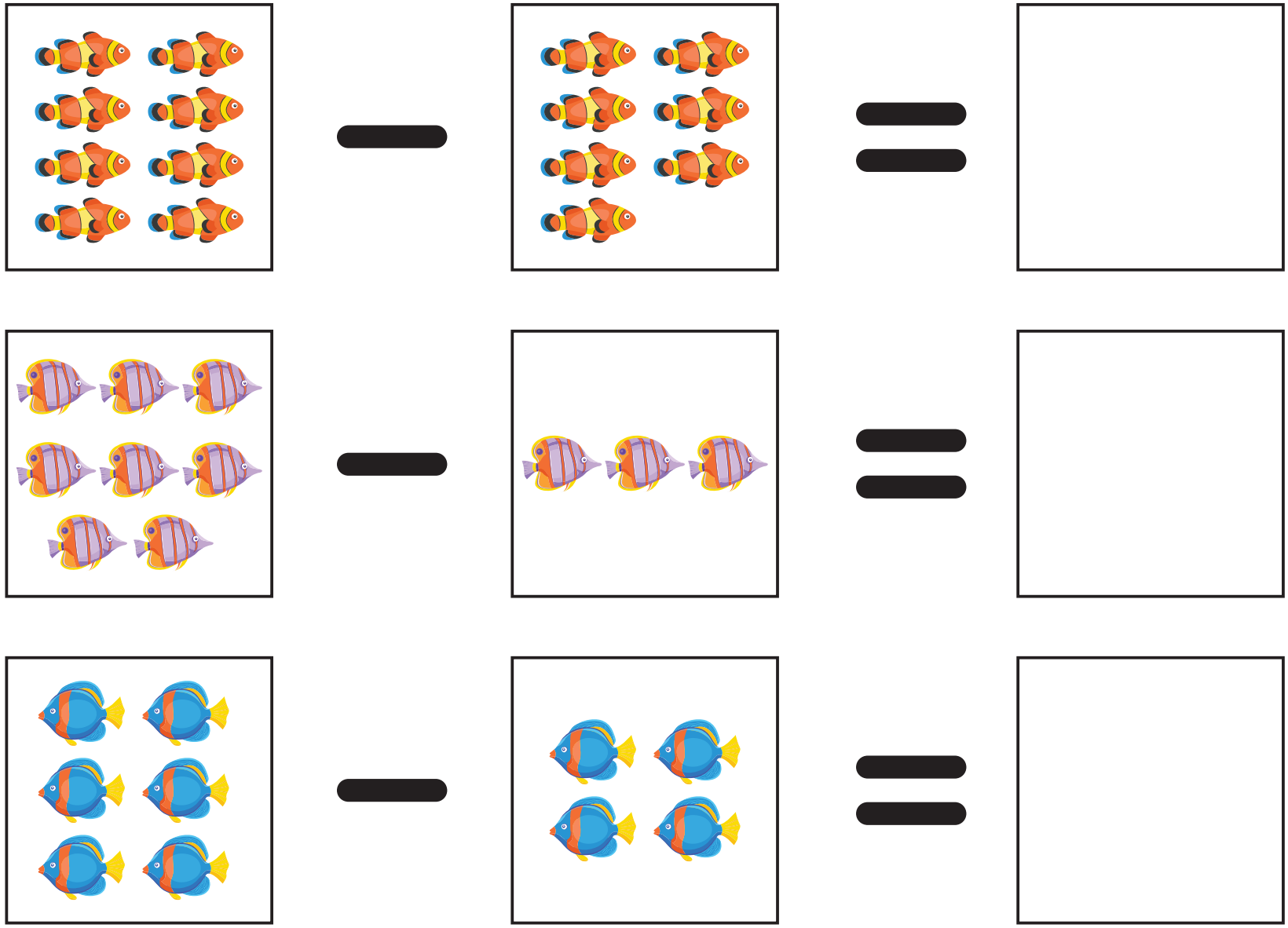

COLEÇÃO AGRINHO 7

FAÇA COMO O MODELO.

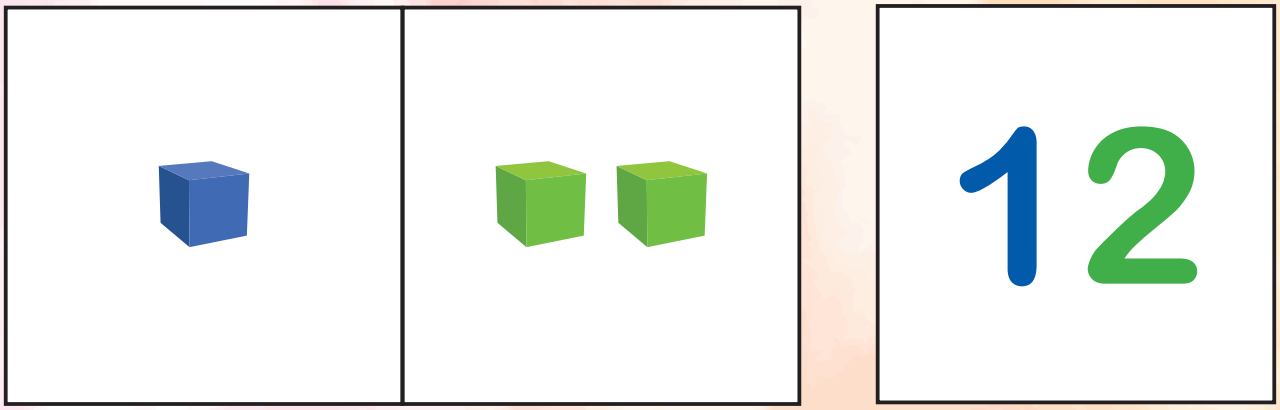

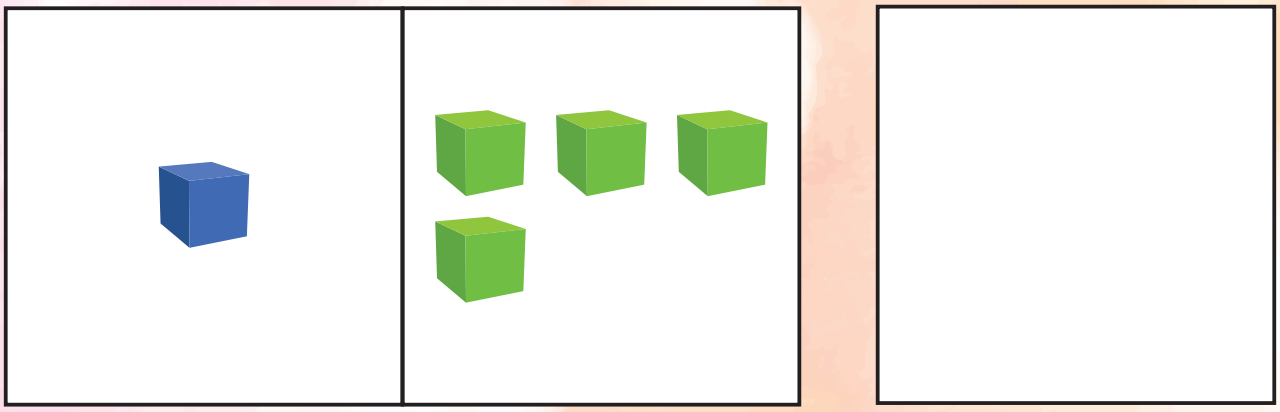

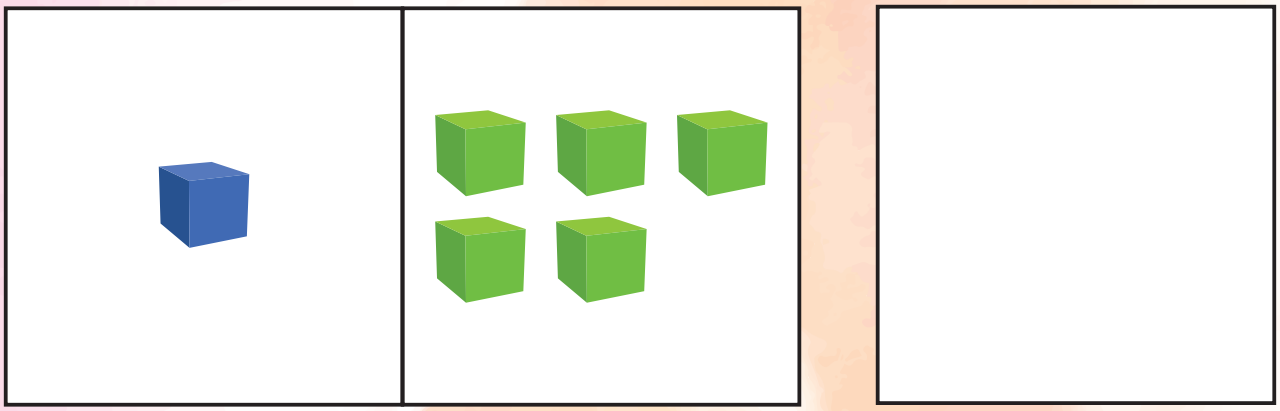

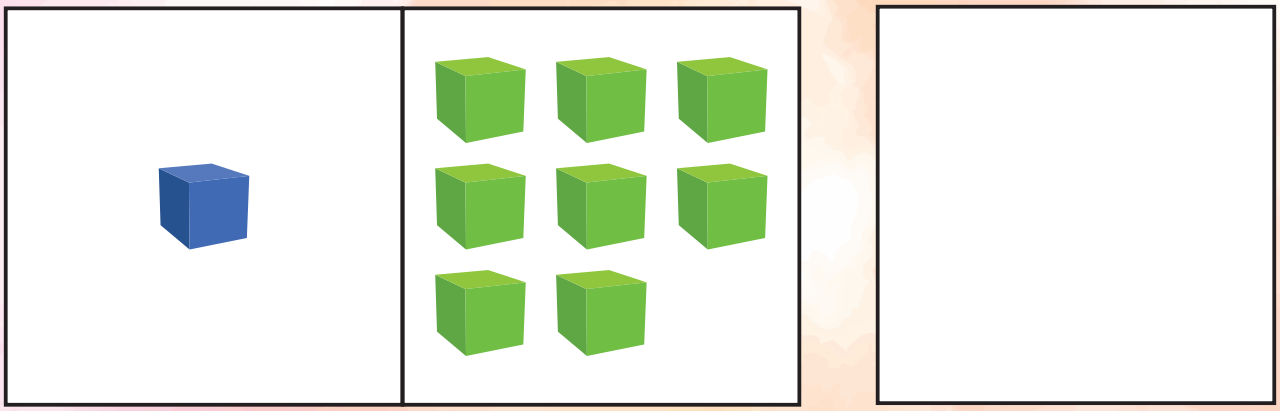

FAÇA COMO O MODELO.

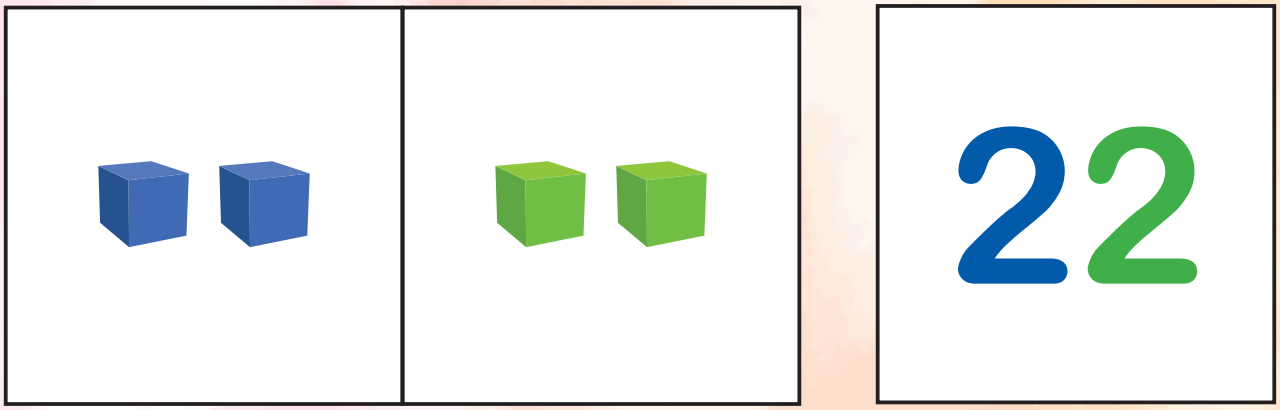

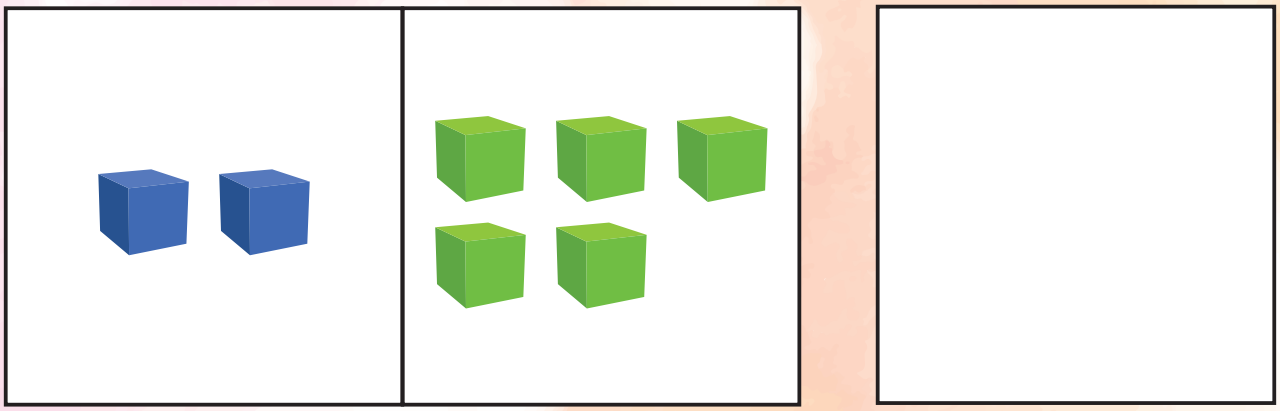

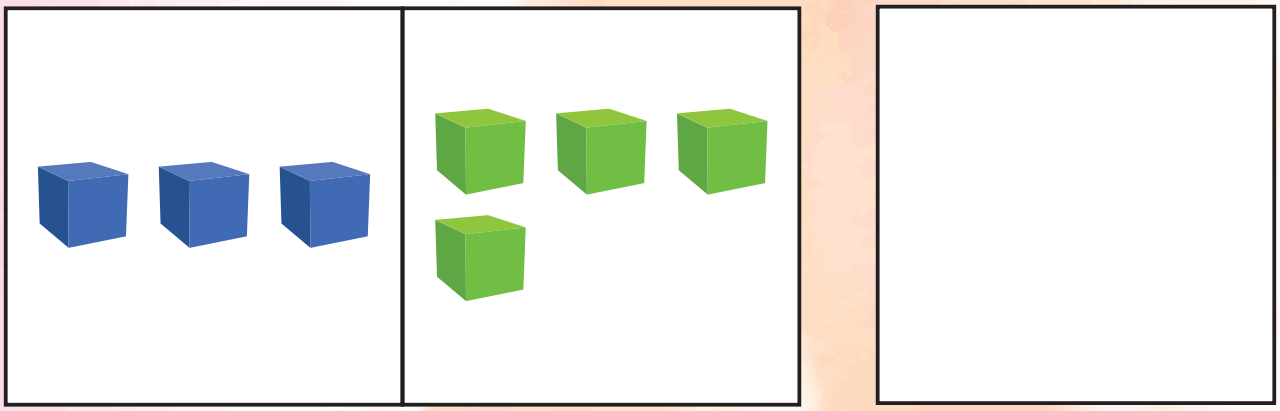

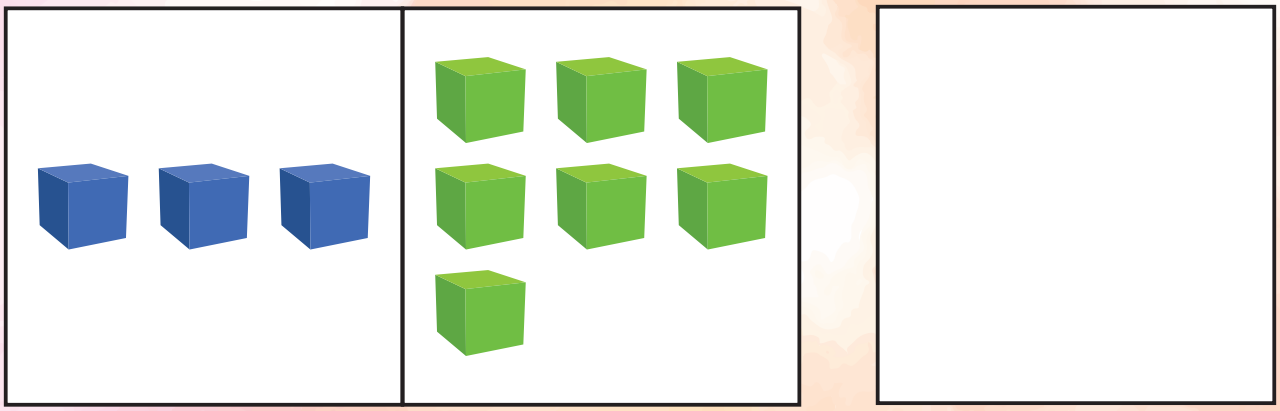

FAÇA COMO O MODELO.

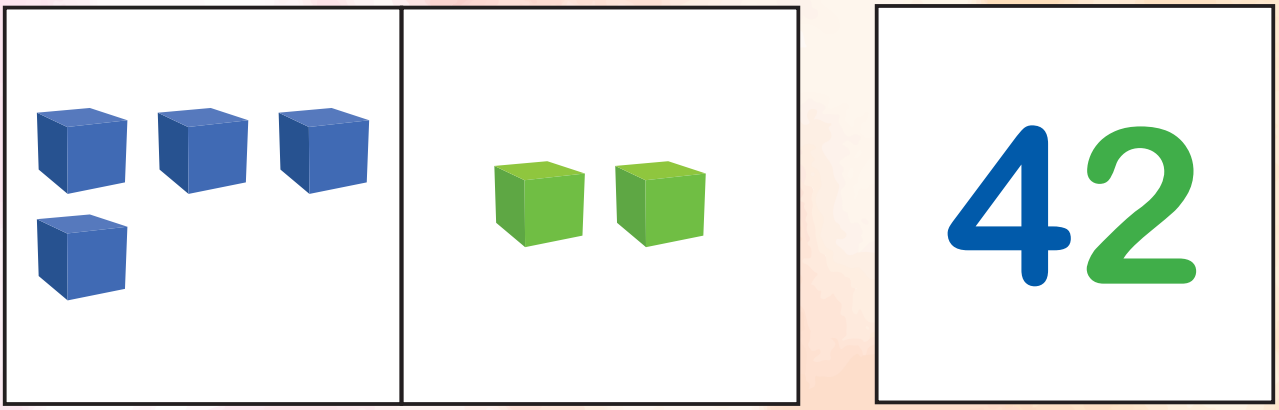

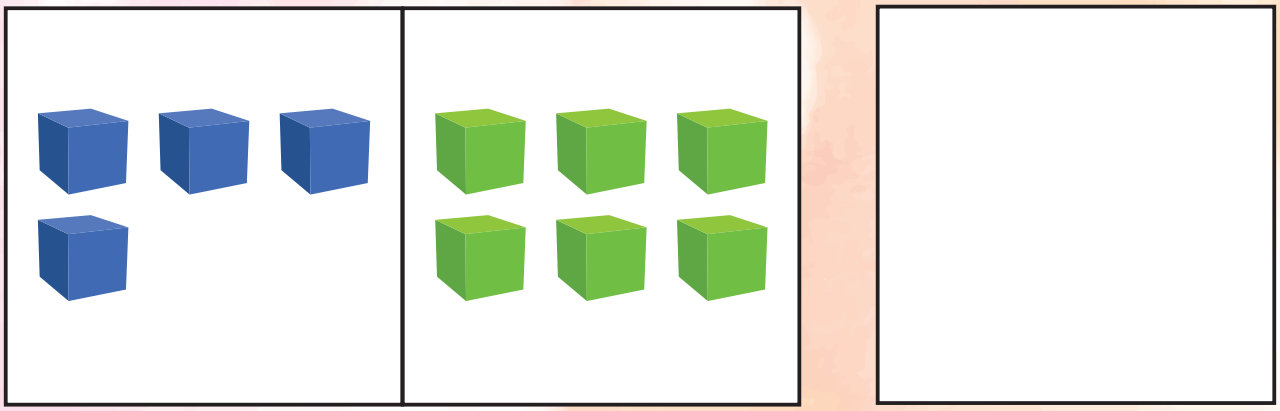

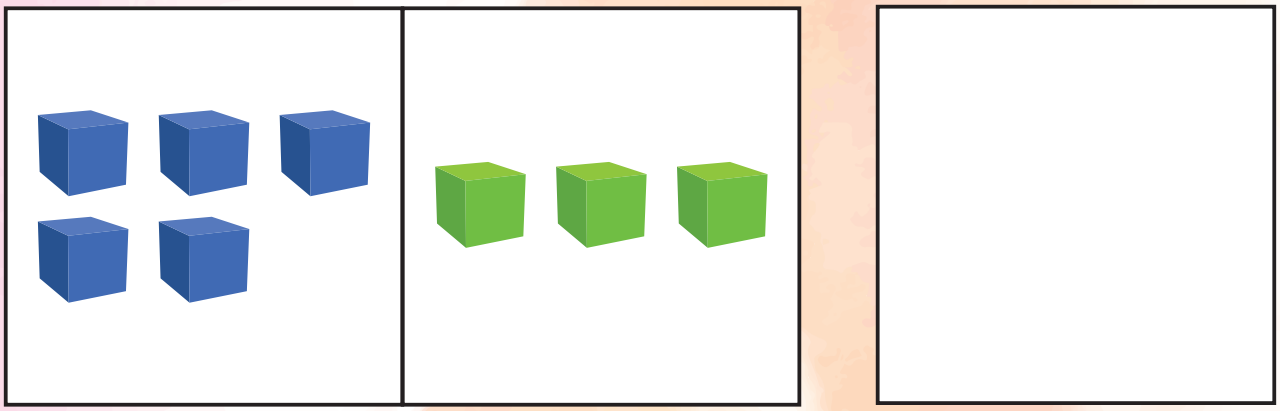

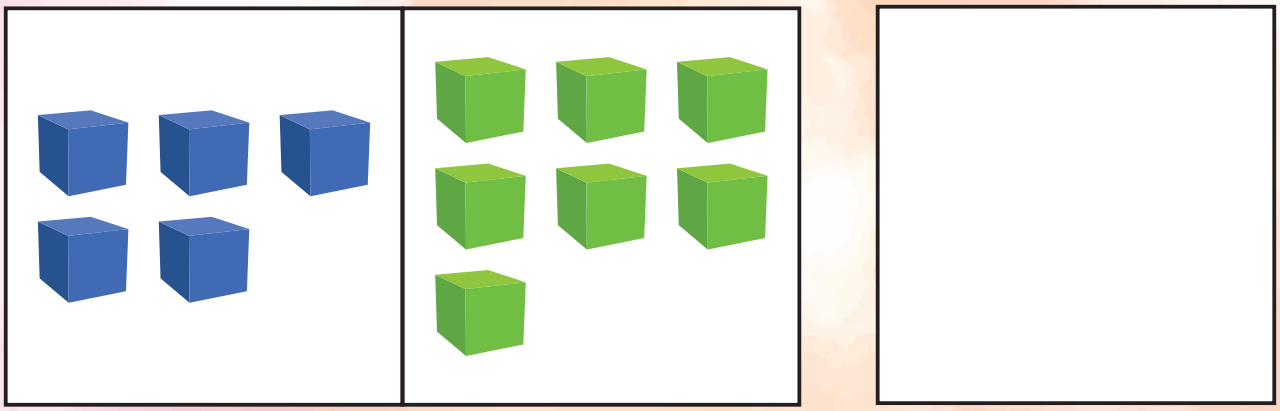

FAÇA COMO O MODELO.

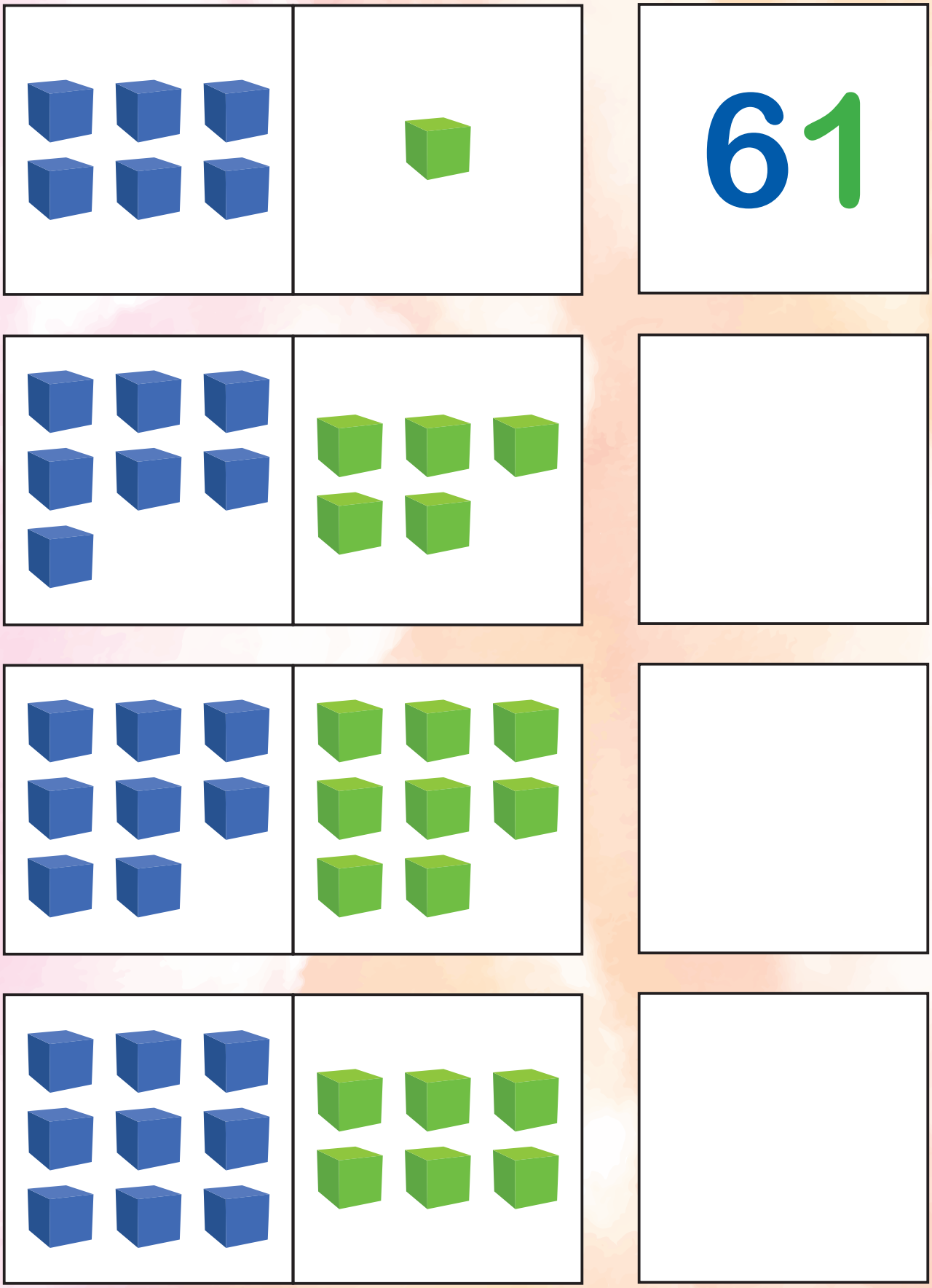

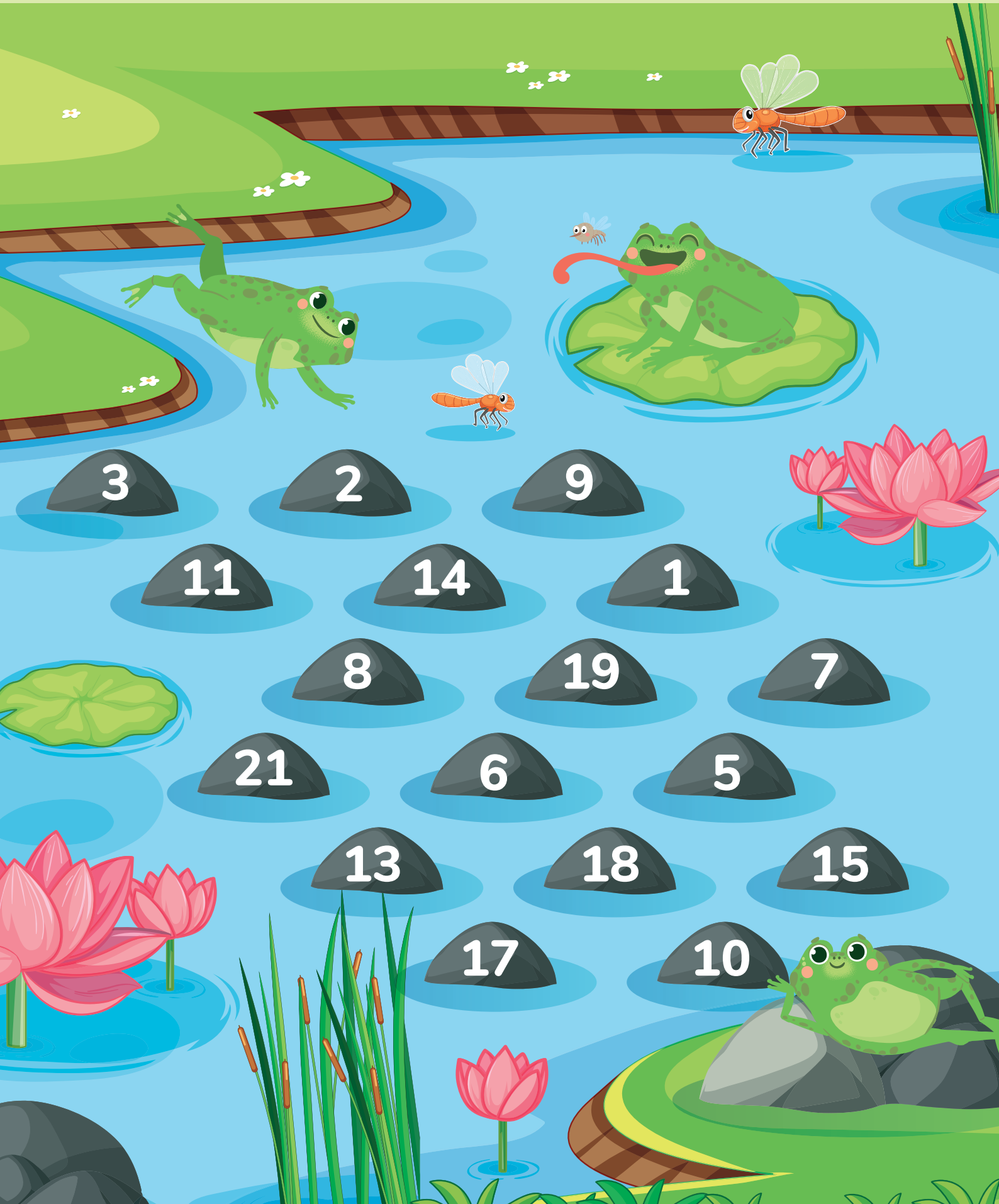

O SAPO PRECISA ATRAVESSAR A LAGOA. AJUDE-O MARCANDO O CAMINHO DAS PEDRAS COM NÚMEROS PARES.

O SAPO PRECISA ATRAVESSAR A LAGOA. AJUDE-O MARCANDO O CAMINHO DAS PEDRAS COM NÚMEROS ÍMPARES.

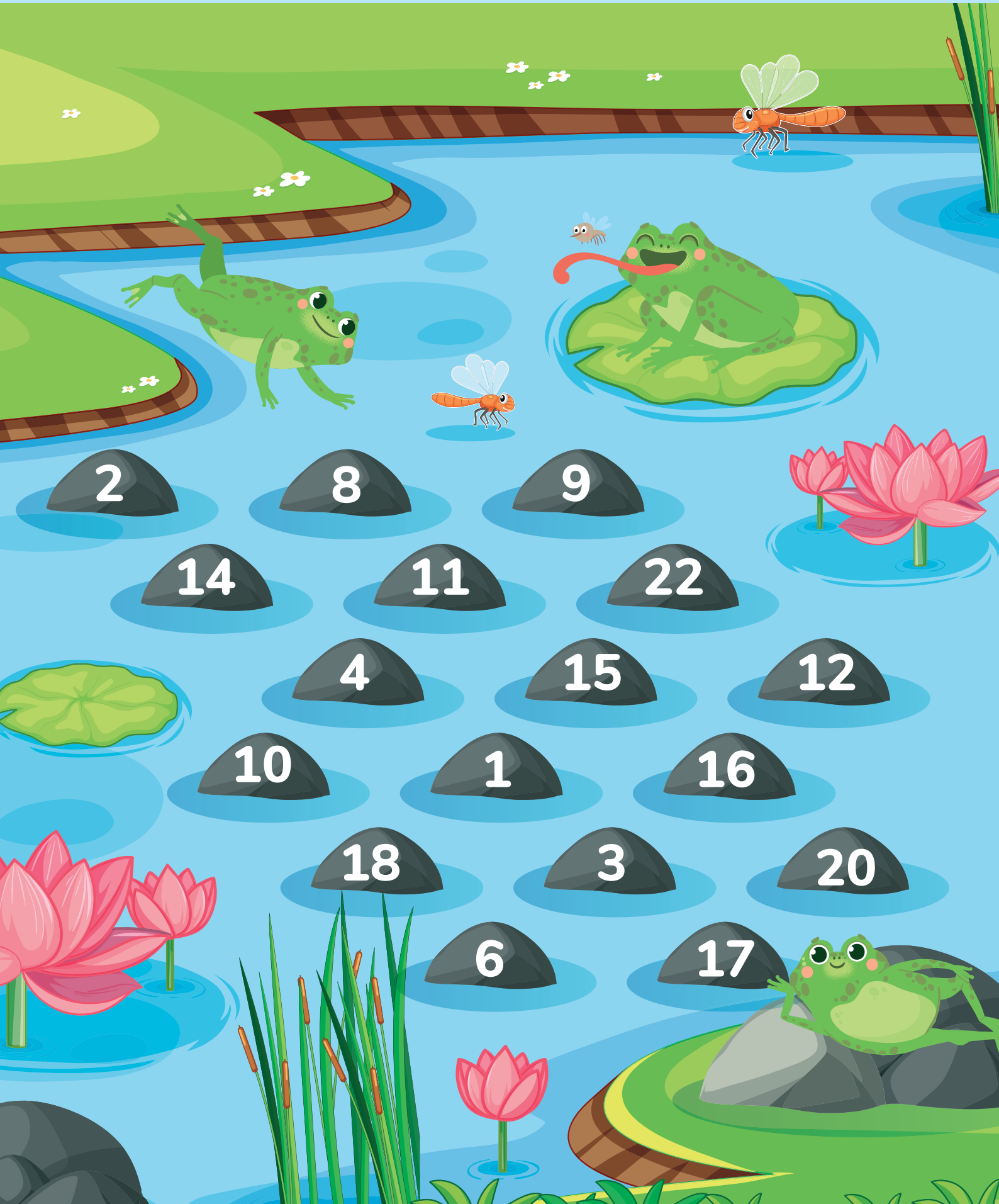

COMPLETE ESSAS CONTAS COM OS SÍMBOLOS DE + E -

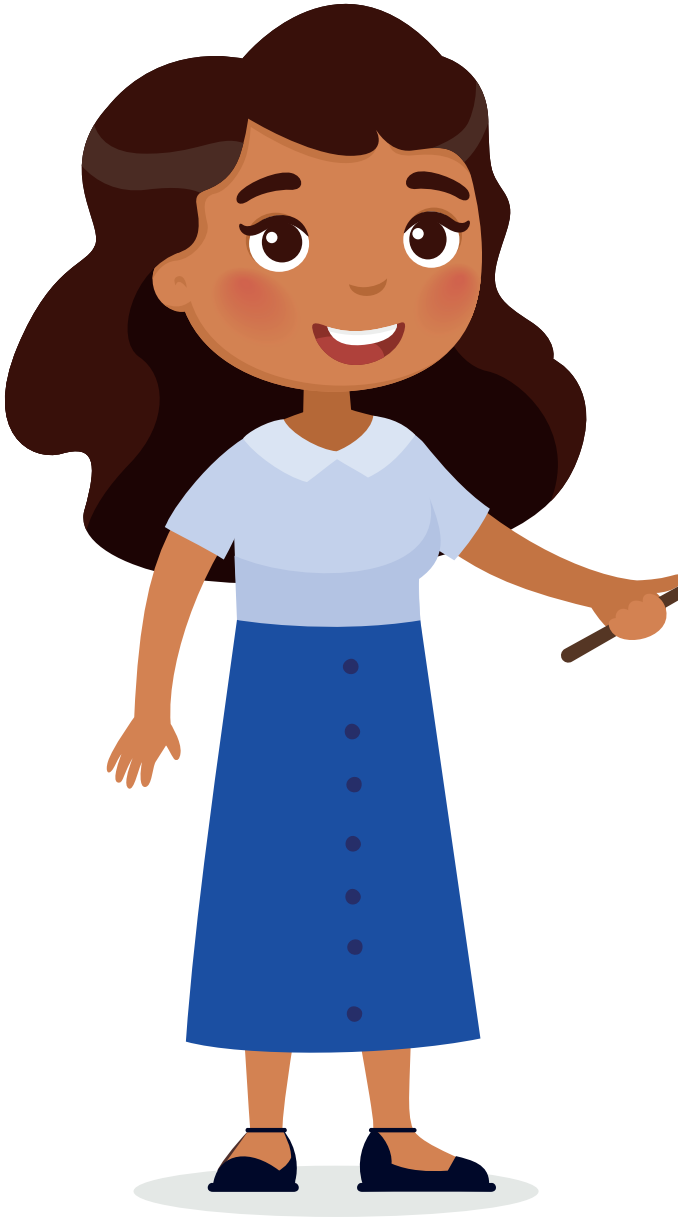

5	☐	5	=	10
13	☐	10	=	3
7	☐	3	=	4
8	☐	6	=	14
9	☐	2	=	11

SENAR – ADMINISTRAÇÃO REGIONAL
DO ESTADO DO PARANÁ

CONSELHO ADMINISTRATIVO

Presidente
Ágide Meneguette

Membros Titulares
Rosanne Curi Zarattini
Nelson Costa
Darci Piana
Alexandre Leal dos Santos

Membros Suplentes
Livaldo Gemin
Robson Mafioletti
Ari Faria Bittencourt
Ivone Francisca de Souza

CONSELHO FISCAL

Membros Titulares
Sebastião Olímpio Santaroza
Paulo José Buso Junior
Carlos Alberto Gabiatto

Membros Suplentes
Ana Thereza da Costa Ribeiro
Aristeu Sakamoto
Aparecido Callegari

Torres, Patrícia Lupion
T693 Atividades de matemática / Patrícia Lupion Torres. — Curitiba : SENAR AR/PR, 2022.
35 f. : il. ; 30 cm. (Coleção Agrinho 7)

ISBN 978-65-88733-31-8

1. Ensino fundamental. 2. Temas transversais. 3. Alfabetização - Matemática. I. Título.

CDD: 372.7
CDU: 372.47

Bibliotecária responsável: Luzia Glinski Kintopp - CRB/9 - 1535

Nenhuma parte desta publicação poderá ser reproduzida, por qualquer meio, sem a autorização do editor.

IMPRESSO NO BRASIL - DISTRIBUIÇÃO GRATUITA

COLEÇÃO AGRINHO:
ATIVIDADES DE MATEMÁTICA

Depósito legal na CENAGRI, conforme Portaria Interministerial n.164, datada de 22 de julho de 1994 e junto a Fundação Biblioteca Nacional e Centro de Editoração, Documentação e Informação Técnica do SENAR AR-PR

Autora: Patrícia Lupion Torres

Coordenação Pedagógica: Patrícia Lupion Torres

Coordenação Gráfica: Carlos Manoel Machado Guimarães Filho

Coordenação Editorial: Patrícia Lupion Torres

Projeto Gráfico e Diagramação: Glauce Midori Nakamura

Ilustração Envelope: Ana Carolina de Bassi

Ilustrações: Ana Carolina de Bassi (personagens), Banco de imagem Freepik

Logotipo Coleção Agrinho: Ana Carolina de Bassi e Glauce Midori Nakamura

Normalização e Revisão Final: CEDITEC – SENAR AR/PR

Revisores:
FEDERAÇÃO DAS APAES DO ESTADO DO PARANÁ
Cacilda Veronesi Jaloto dos Santos
Isabel Cristina Bento Fernandes Gomes

PROGRAMA AGRINHO

SENAR-PR

UM PROGRAMA DE RESPONSABILIDADE DO SISTEMA FAEP E SEUS PARCEIROS

SISTEMA FAEP

SENAR PARANÁ

FAEP FEDERAÇÃO DA AGRICULTURA DO ESTADO DO PARANÁ 60 ANOS

SINDICATO RURAL

PARANÁ GOVERNO DO ESTADO

SECRETARIAS DE ESTADO:
DA EDUCAÇÃO
DA AGRICULTURA E DO ABASTECIMENTO
DO DESENVOLVIMENTO SUSTENTÁVEL
DA JUSTIÇA E CIDADANIA
DA FAZENDA

PREFEITURAS MUNICIPAIS
Por intermédio das Secretarias Municipais de Educação

TJPR TRIBUNAL DE JUSTIÇA DO ESTADO DO PARANÁ

TRT-9ª REGIÃO Paraná

INSTITUTO ÁGUA E TERRA

MPT Ministério Público do Trabalho no Paraná

FEAPAES - PR Federação das APAEs do Estado

MINISTÉRIO DO TRABALHO E EMPREGO

GOVERNO DO BRASIL DO LADO DO POVO BRASILEIRO